عملی ریاضی

(لومړی حصه)

د اول جماعت د پاره

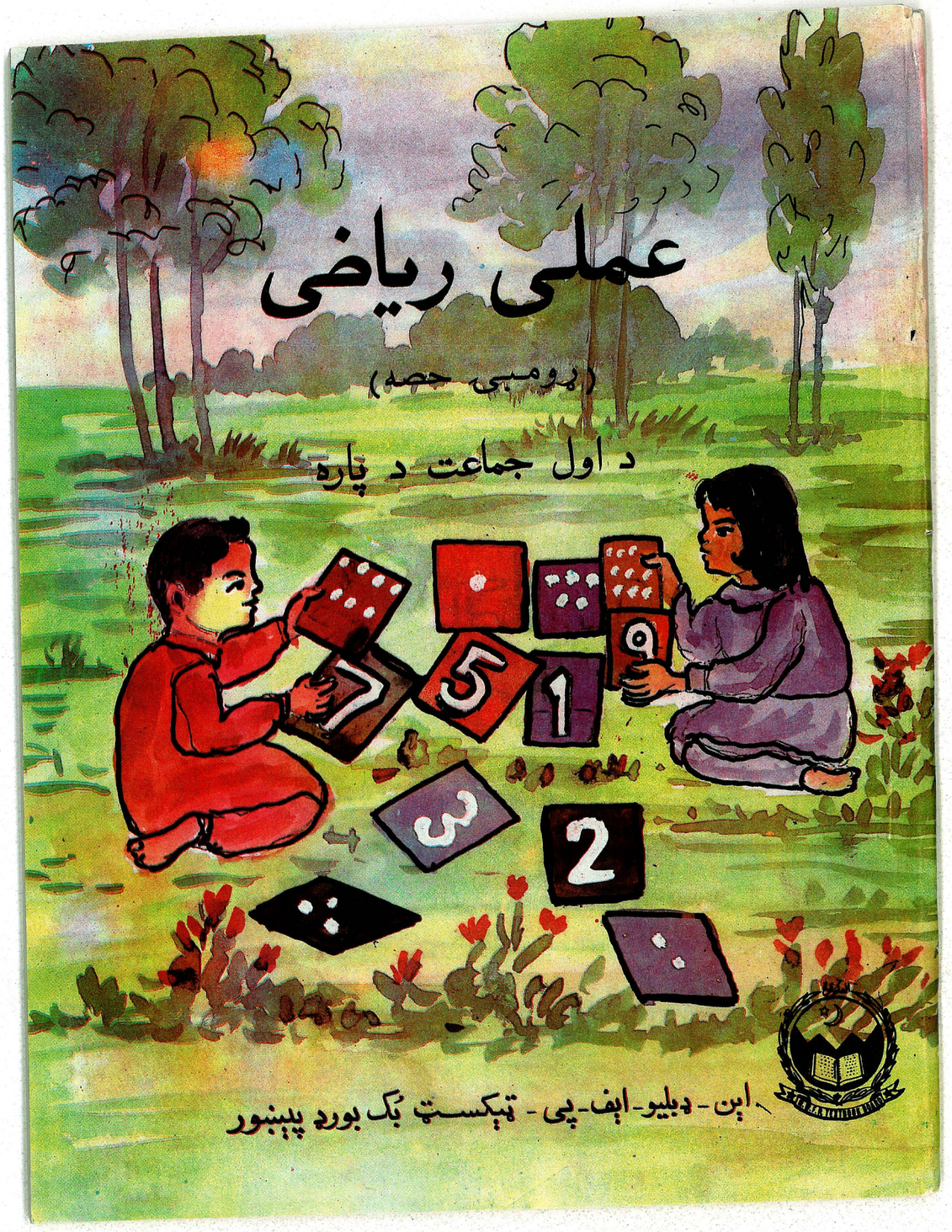

اپن - ډبلیو - اېف - پی - ټیکسټ بک بورډ پېښور

عملی ریاضی

(رومبی حصه)

د اول جماعت د پاره

این - ډبلیو - ایف - پی - ټیکسټ بک بورډ پېښور

عملی ریاضی (پښتو)

ټول حقوق د این - دبلیو - ایف - پی ټیکسټ بُک بورډ په حق کښې محفوظ دی

د وفاقی وزارت تعلیم د چیټی نمبر F_No. 4_9/92_PEP_III مطابق منظوره کړے شوې ده -

دا کتاب د تعلیمی کال 99-1998 دبعضې ضلعو د ټولو پرائمری سکولونو د پاره د تجرباتی نصابی کتاب په طور

- نظامت تعلیم پرائمری صوبه سرحد
- این - ډبلیو - ایف - پی ټیکسټ بُک بورډ او
- پاک - جرمن اداره د تکنیکی امداد د پاره

په مشترکه تعاون تیار کړے شوې ده -

مصنفین :- مسز شاهده بانو ، مسز تسنیم حفیظ ، سراج محمد ، ارشد علی ، ایاز خان ، نصیر احمد

مطبع - میسرز پاور پرنٹرز - پشاور

دې ماحول کښې رنګونه وښایئ!

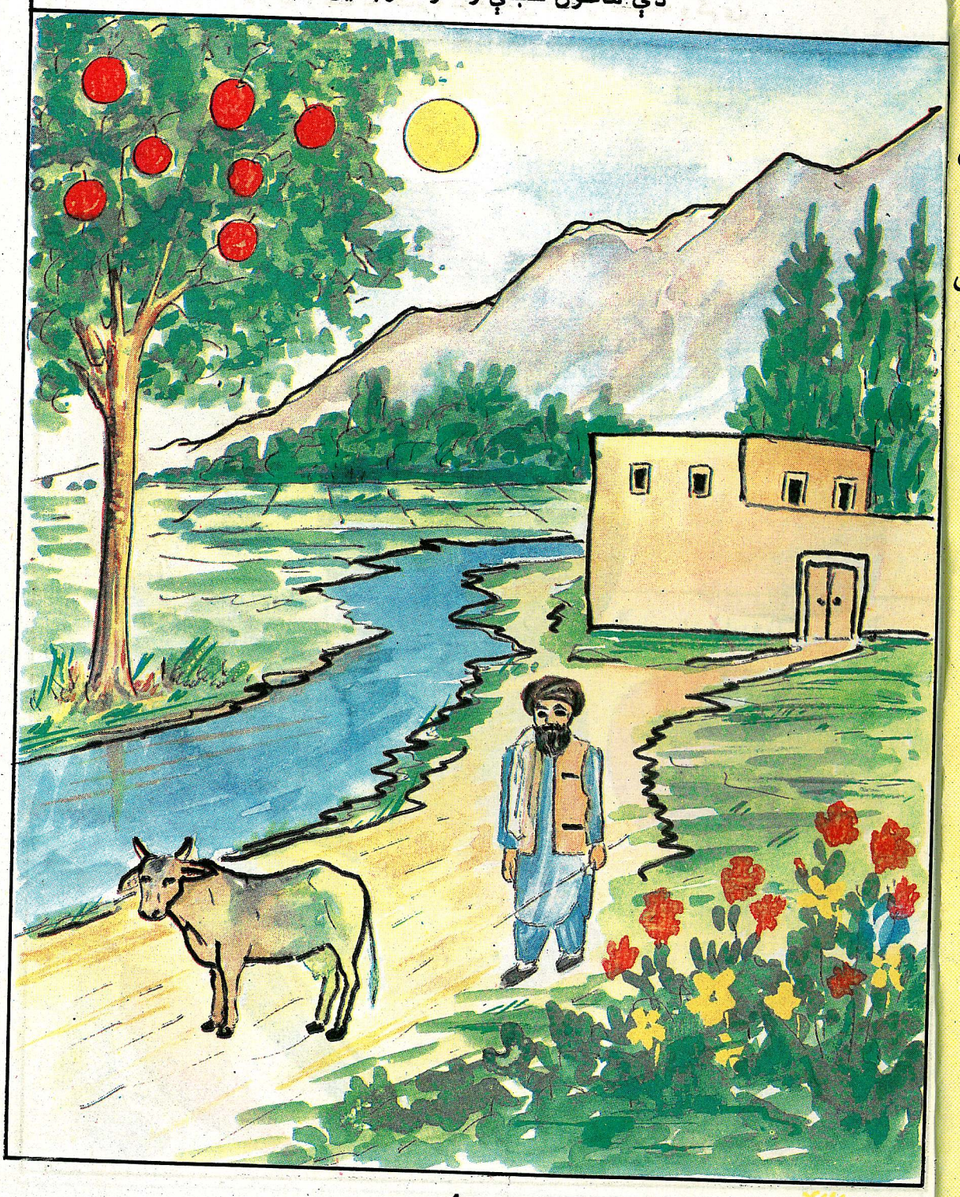

د زیر رنګ په څیزونو باندې دا (✓) نخښه وکړئ.

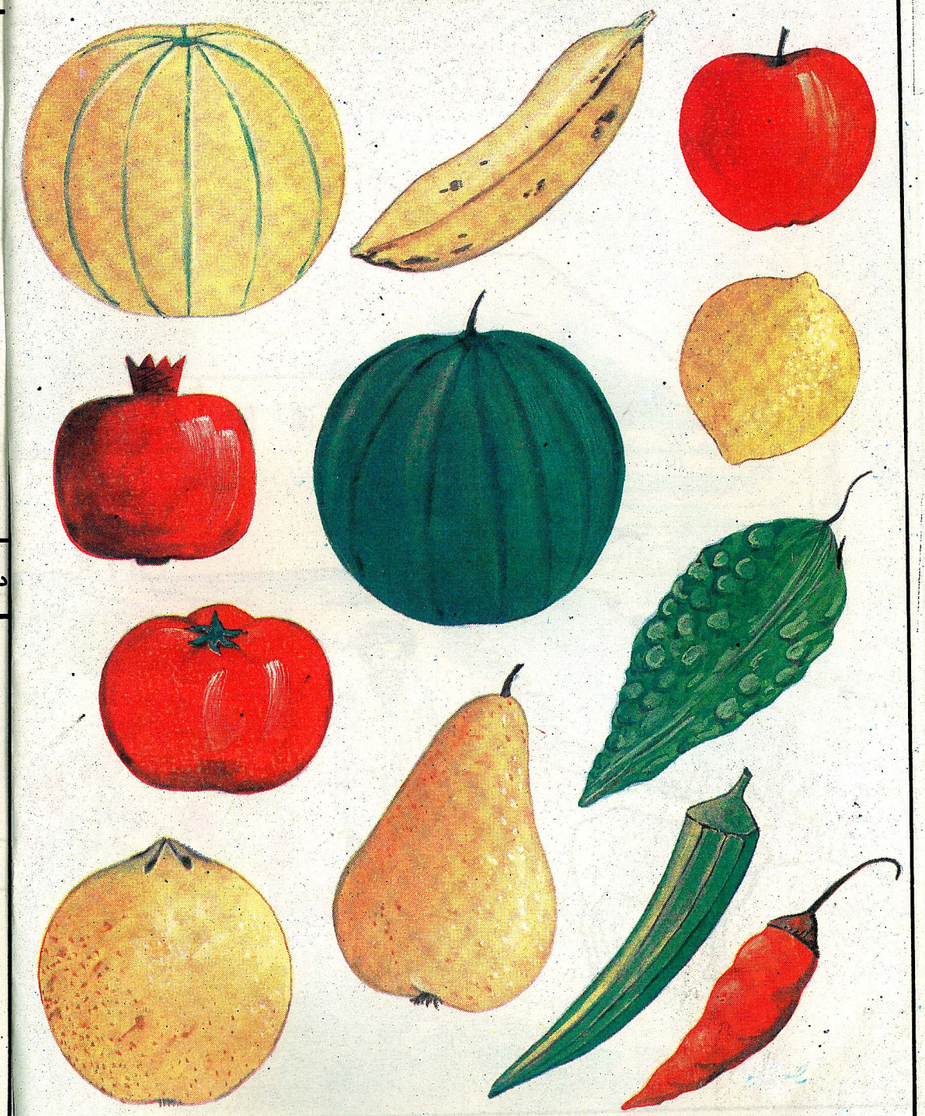

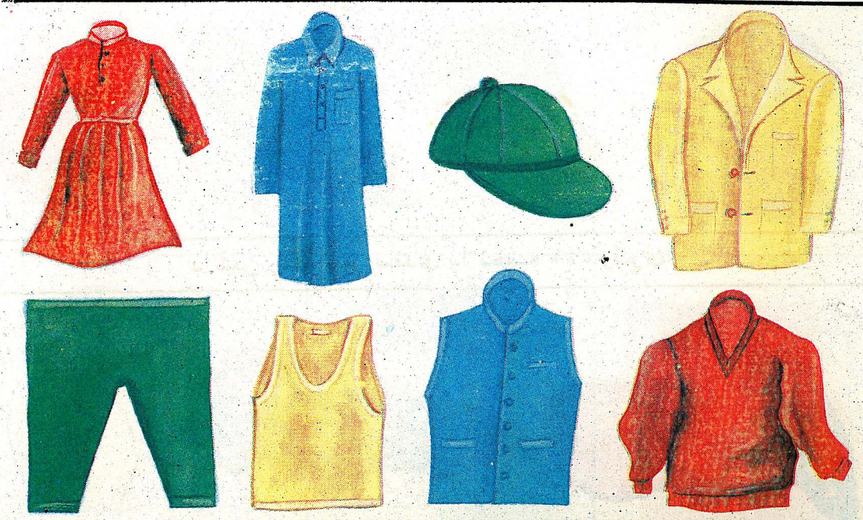

د سور رنګ په څیزونو دا (✓)، او په شین رنګ دا نخښه (X)، وکړئ او اسمانی رنګ څیزونو نه دائره (O) تاوکړئ!

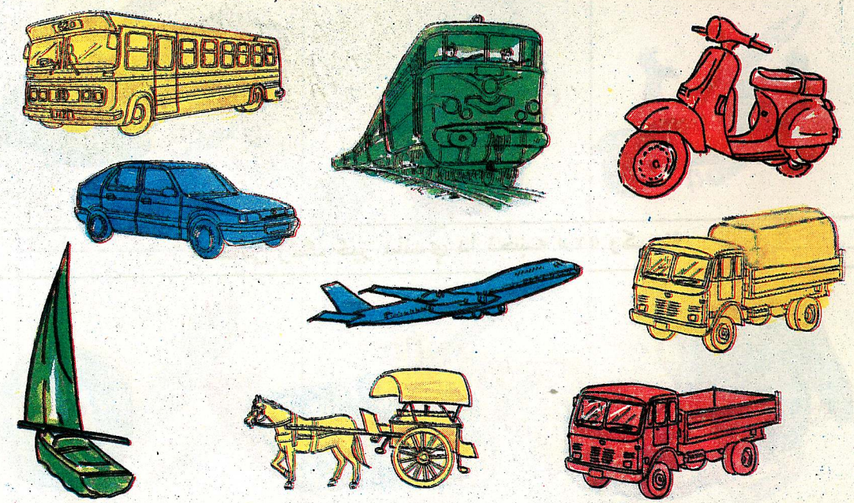

د زیړ رنګ څیزونو باندې دا (✓)، او سور رنګ څیزونو باندې دا نخښه (X)، وکړئ او اسمانی رنګ څیزونو نه دائره چاپېره کړئ!

جائزه د1،

د زړو رنګ څیز باندې دا نخښه «x» وکړئ!

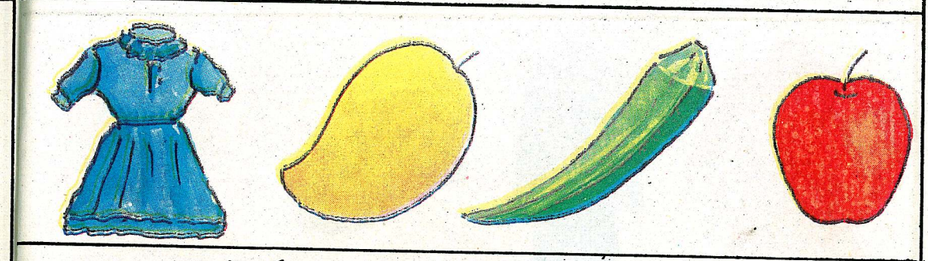

د شین رنګ څیز باندې دا نخښه «x» وکړئ!

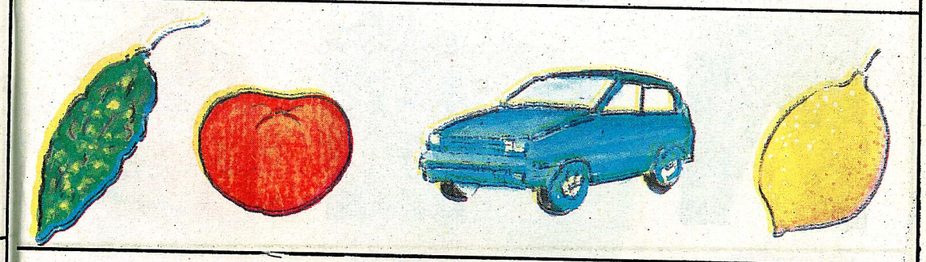

د سور رنګ څیز باندې دا نخښه «x» وکړئ!

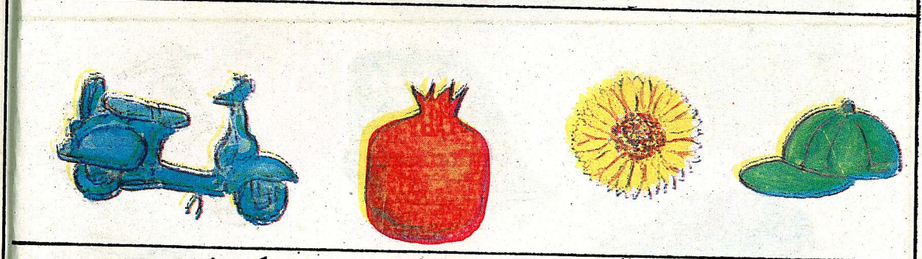

اسمانی رنګ څیز باندې دا نخښه «x» وکړئ!

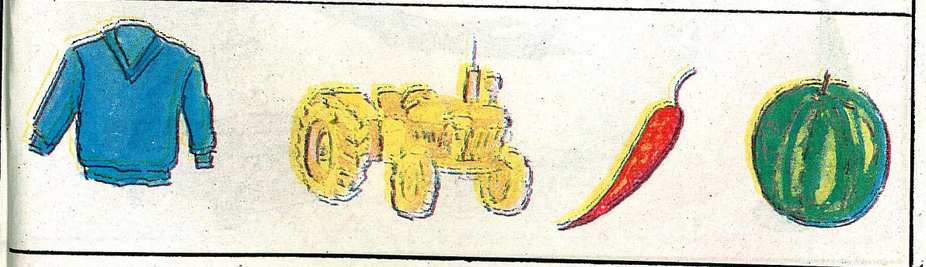

ورکوټو څیزونو باندې دا نخښه «✓» وکړئ!

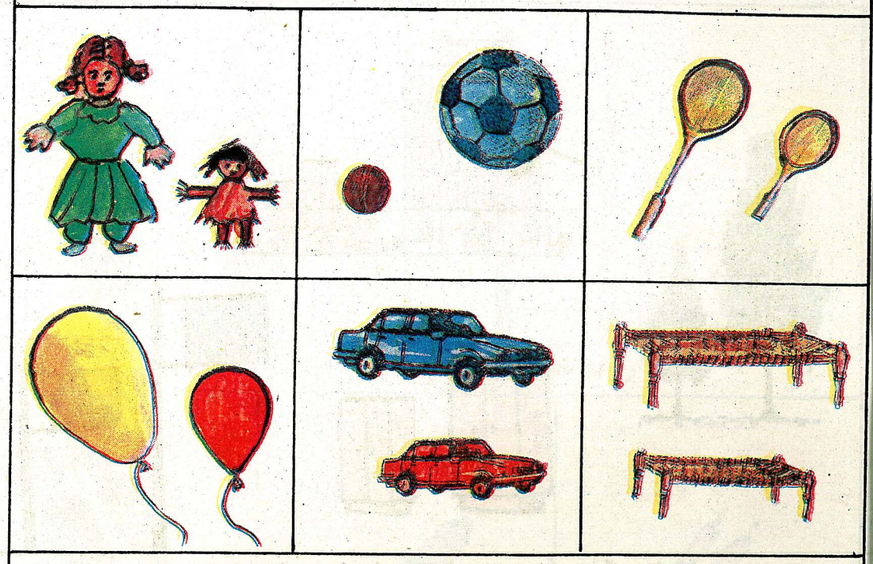

اوږدو څیزونو باندې دا نخښه «x» وکړئ!

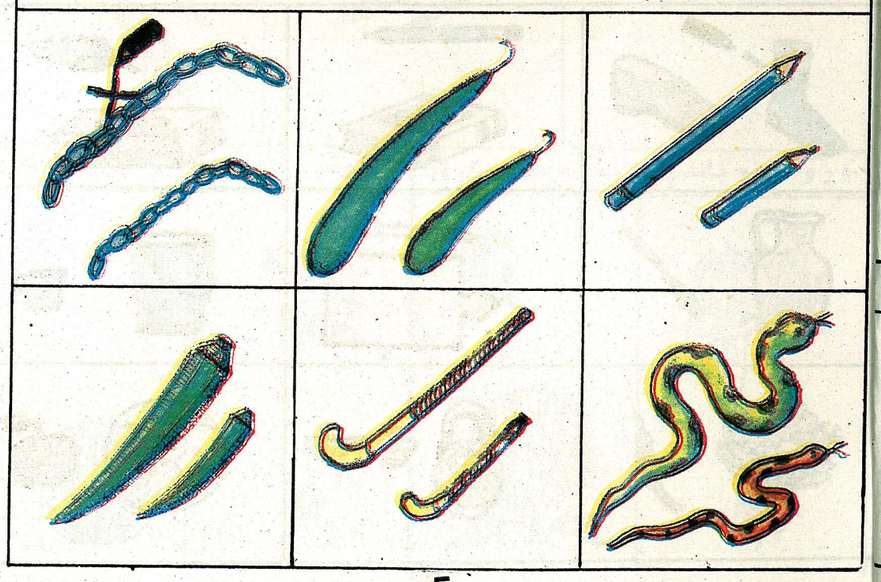

اوچتو څیزونو باندې دا نخښه «✓» وکړئ!

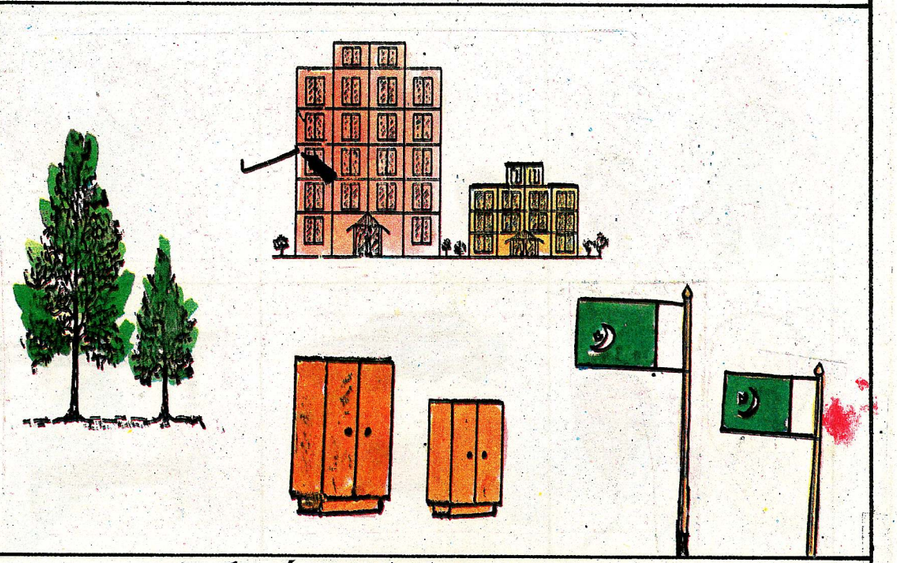

سپکو څیزونو باندې دا نخښه «✓» وکړئ!

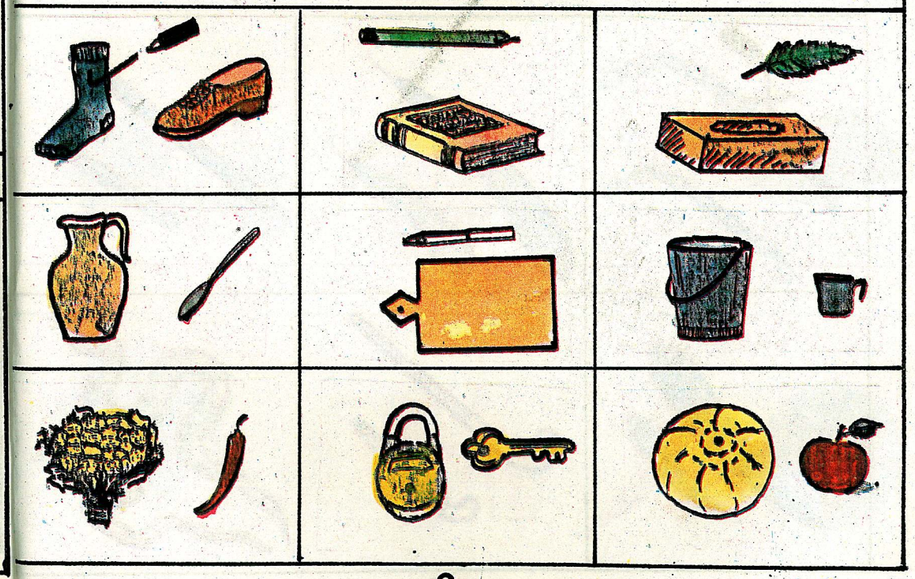

جائزه 2

وړې اندرپایه باندې دا نخښه «x» وکړئ!

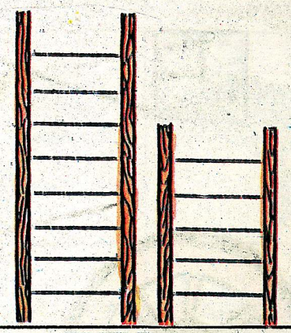

لوړې جینۍ باندې دا نخښه (✓) وکړئ

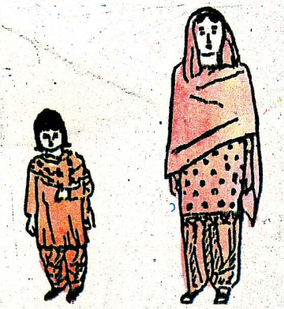

اوږدو څیزونو باندې دا نخښه «✓» وکړئ!

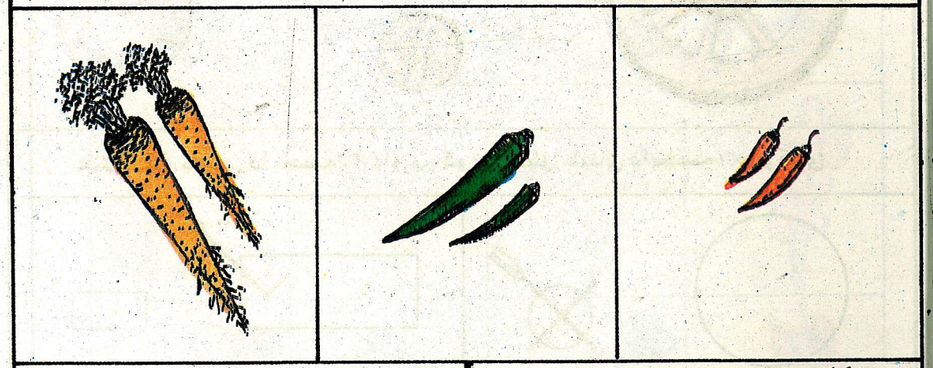

وړو ګلونو باندې دا نخښه «✓» وکړئ!

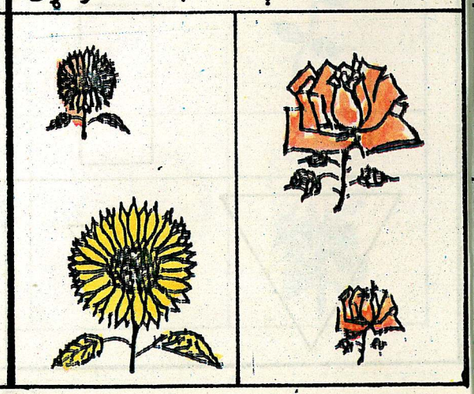

سپکوڅیزونو باندې دا نخښه «x» وکړئ!

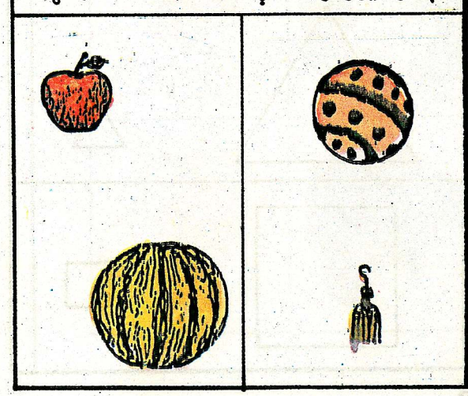

یو شان شکله څیزونه د کرښې په ذریعه یوځائې کړئ!

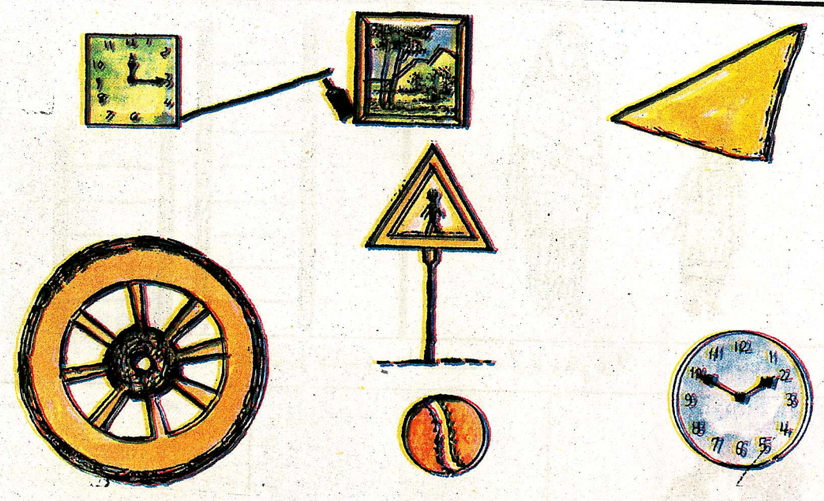

غټ شکل باندې دا نخښه (✓) او وړکوټی شکل باندې دانخښه (×) وکړئ.

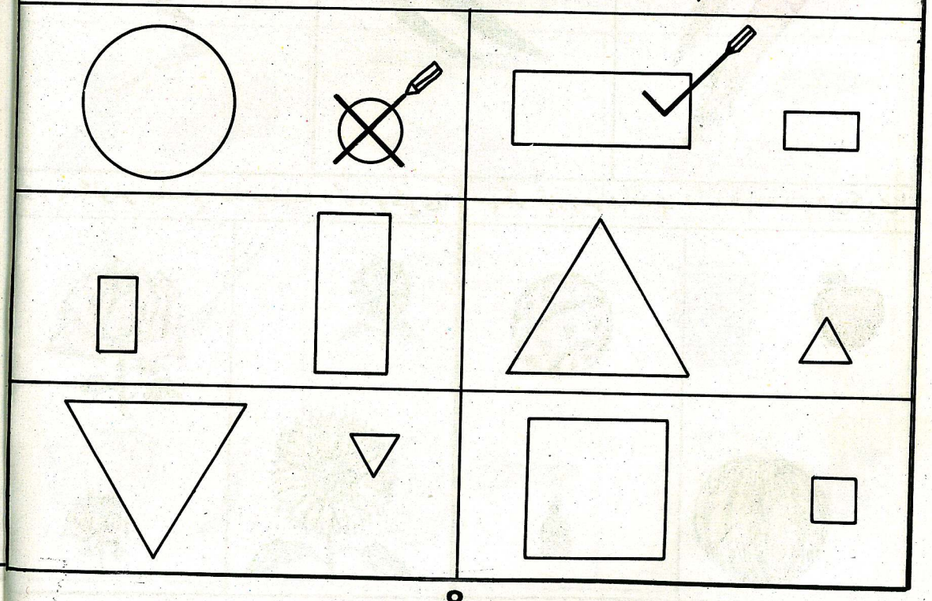

هر قطار کښې یوشان شکله څیزونو باندې دا نخښه «x» وکړئ!

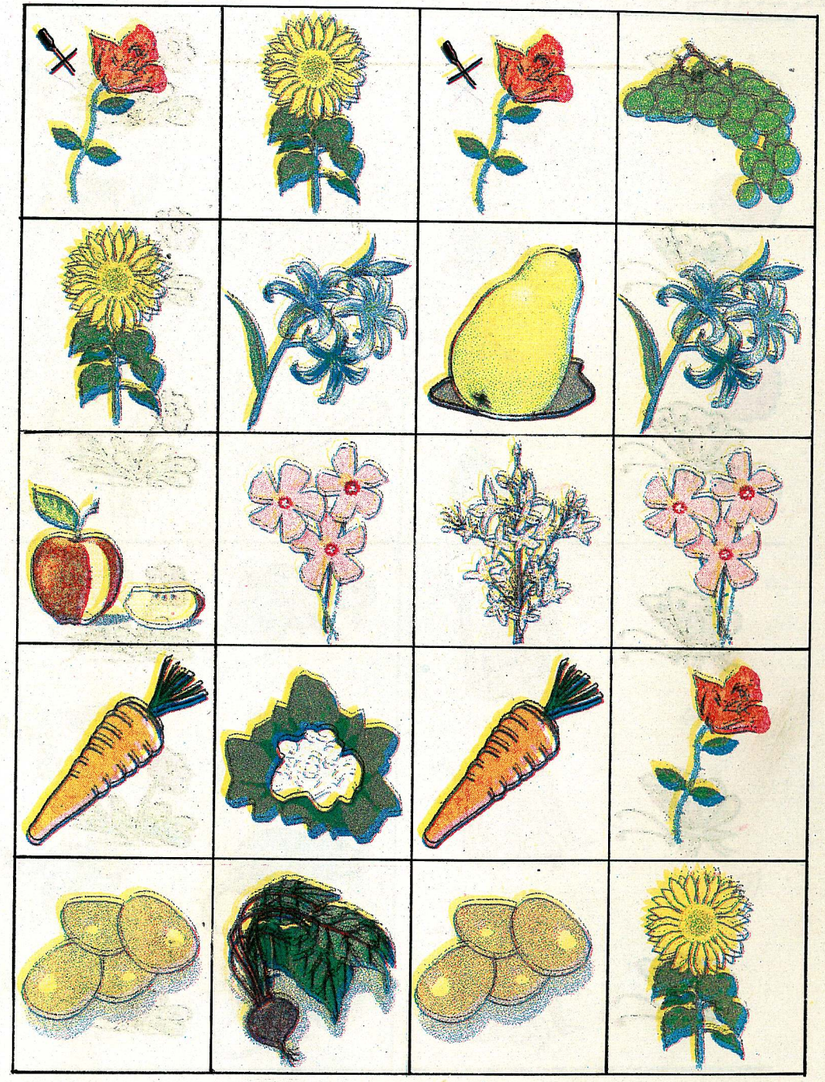

ایا د هر ببوزی (پرپرکی) د پاره گل موجود دے. د کرښې په ذریعه ئې یو ځائې کړئ.

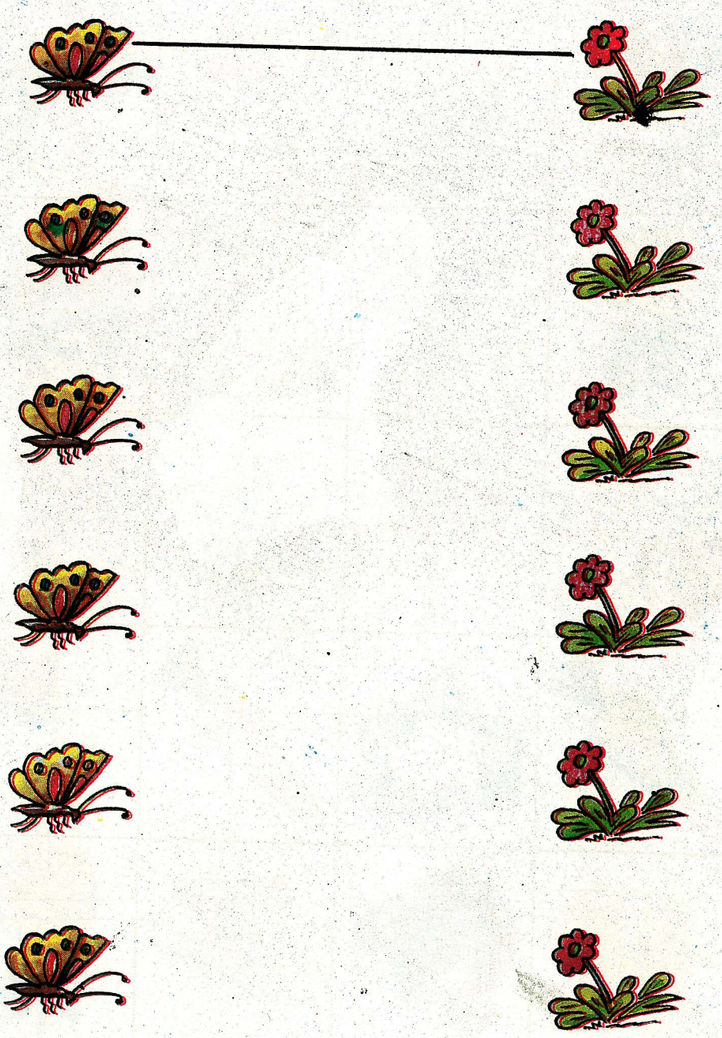

یادهر ساه لرونکی د خوراک د پاره یو څیز موجود دے؟ خوراک سره ئې د کرښې په ذریعه یو ځائې کړئ.

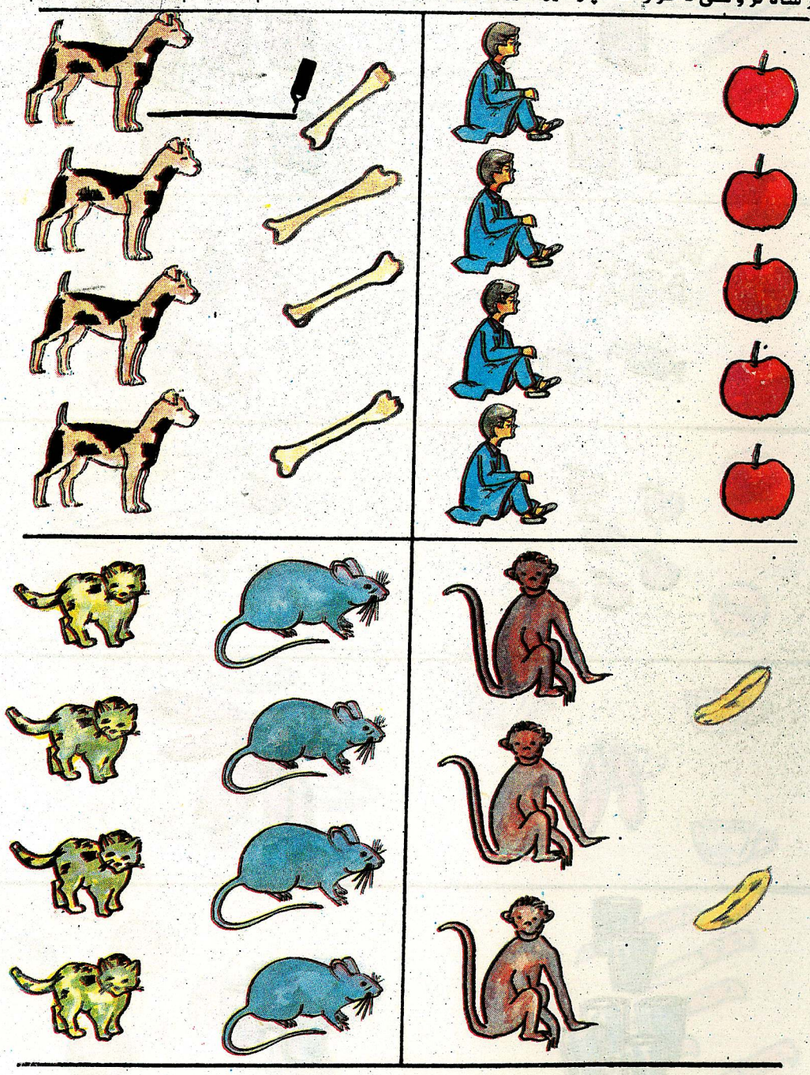

کومه خانه کښې چې ډېر څیزونه دی، دا نخښه (✓) پرې وکړئ!

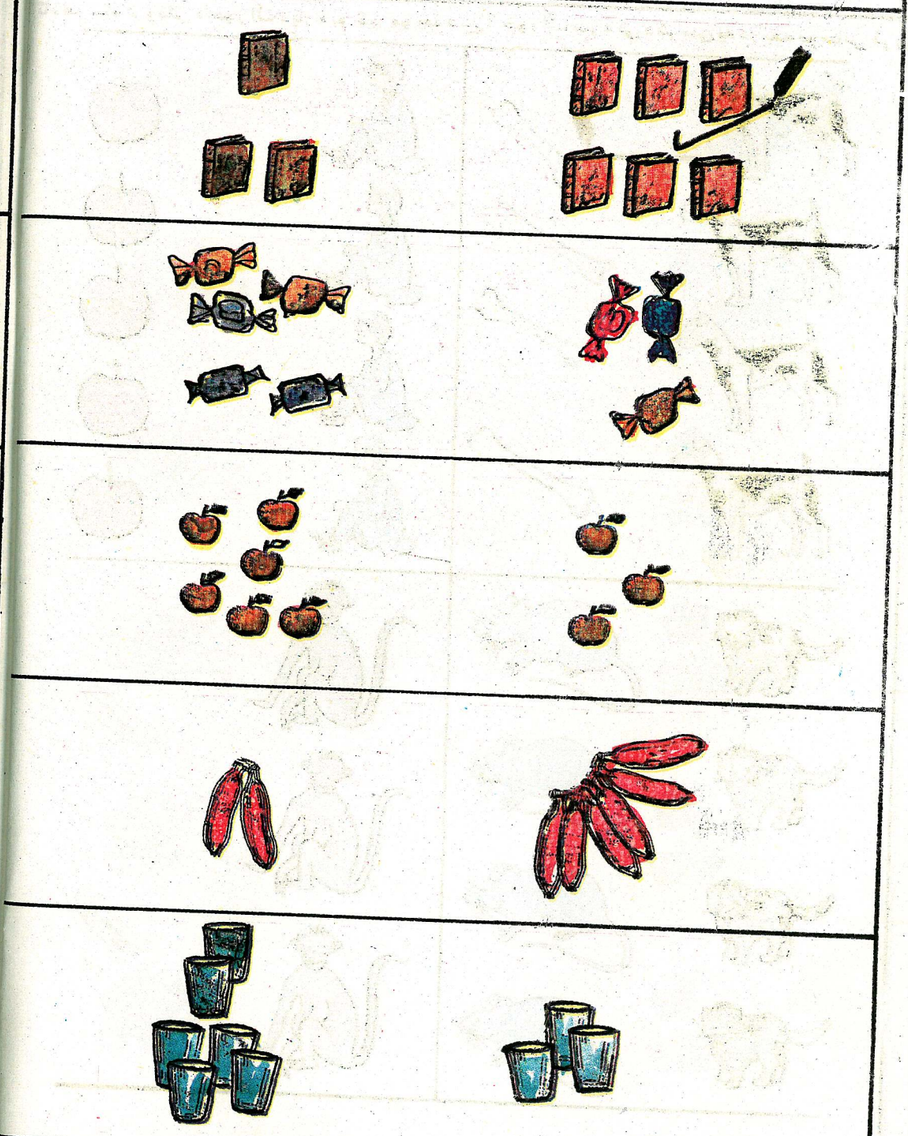

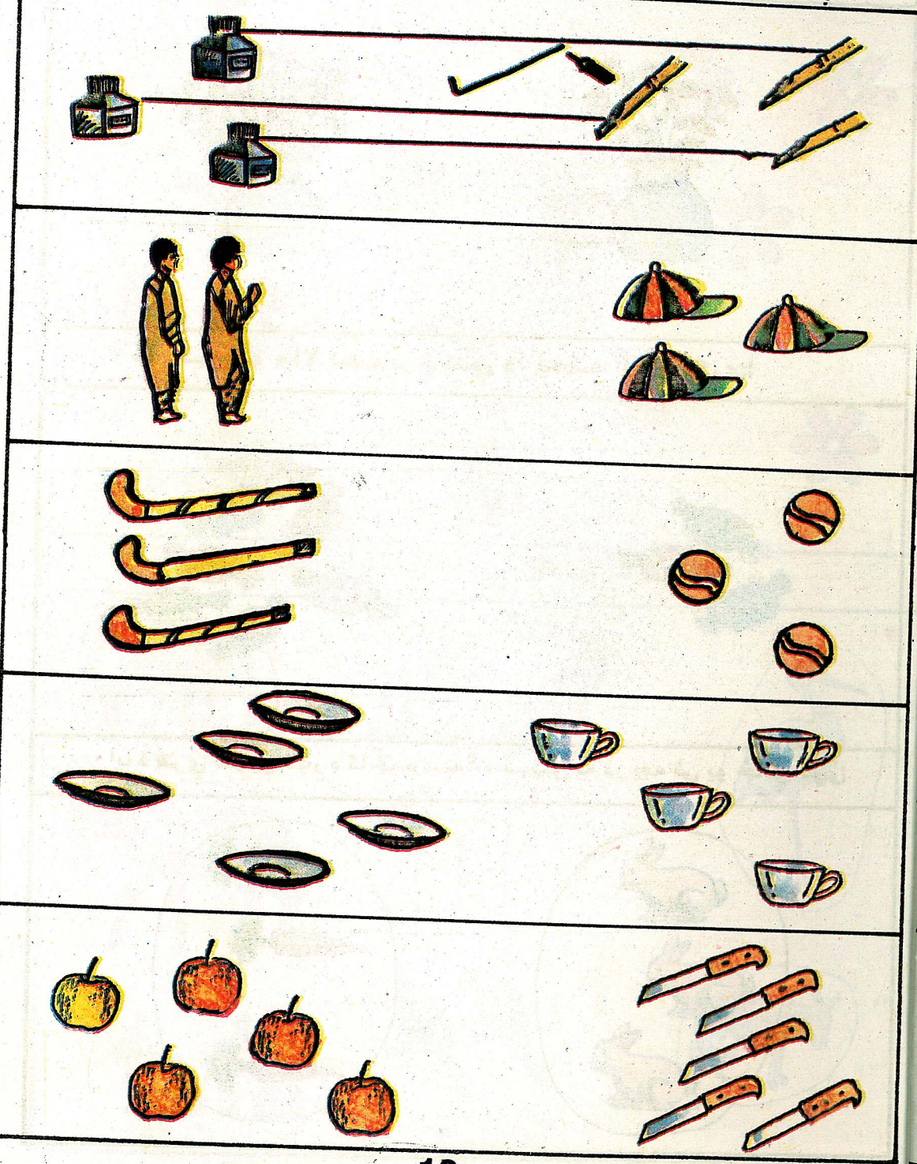

هر څیز خپل متعلقه څیز سره یوځای کړئ او په شمېرکښې د برابر وخیزونو خانه کښې دا نخښه (✓) وکړئ!

جائزه 3،

کوم ګلدان چې ډېر ګلونه لري، دا نخښه (✓) پرې وکړئ!

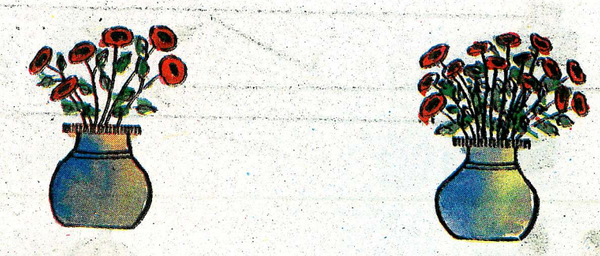

کم څیزونو والا تصویر باندې دا نخښه (✓) وکړئ!

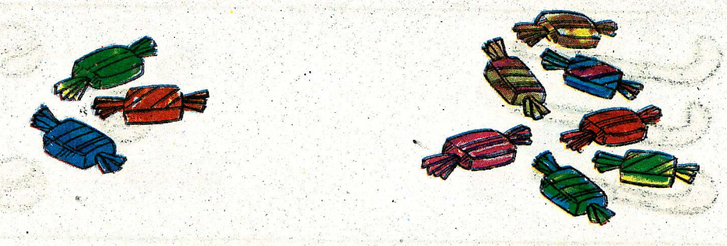

ایا د هرې سویې دپاره ګاڅره شته؟ د کرښې په ذریعه ئې یو ځائې کړئ.

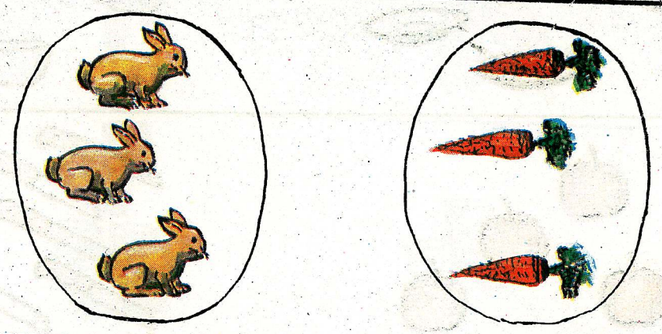

هر یو ګل نه دائره چاپېره کړئ!

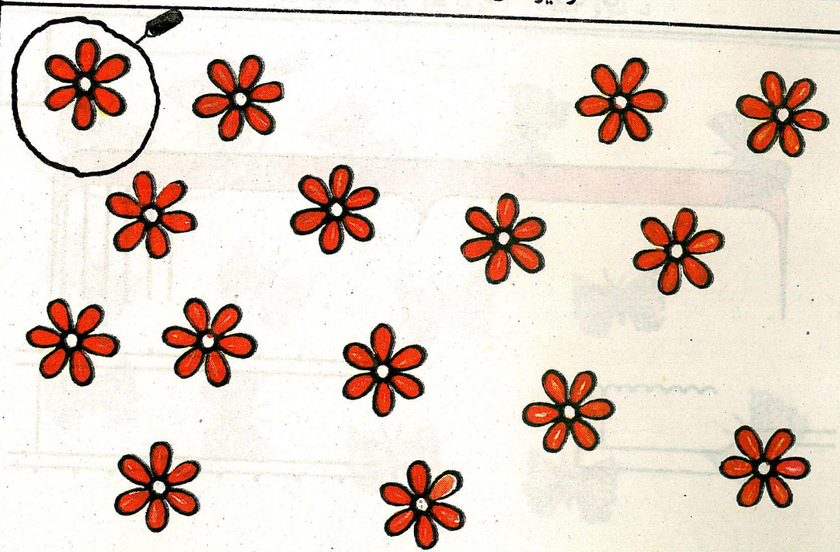

یو څیز عدد سره د کرښې په ذریعه یوځائې کړئ!

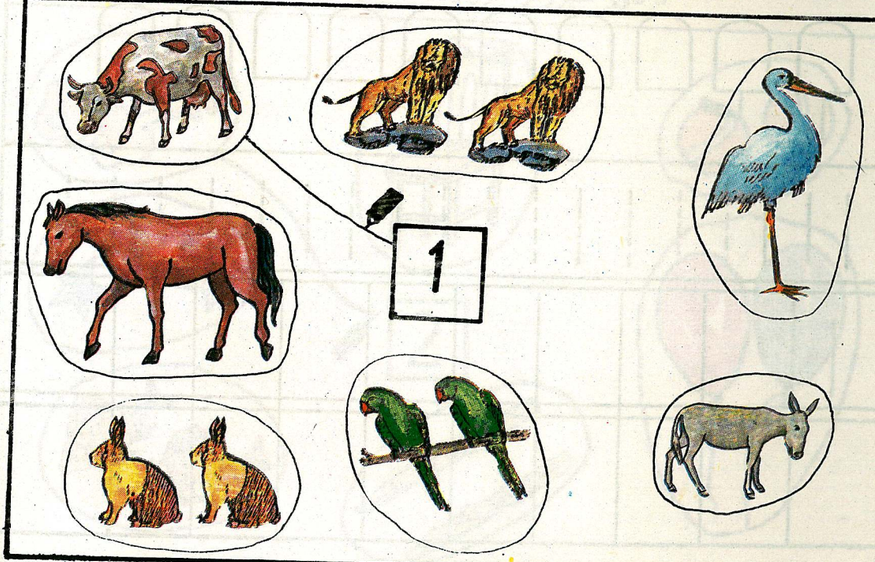

کرښې مکملې کړئ او عدد ولیکئ!

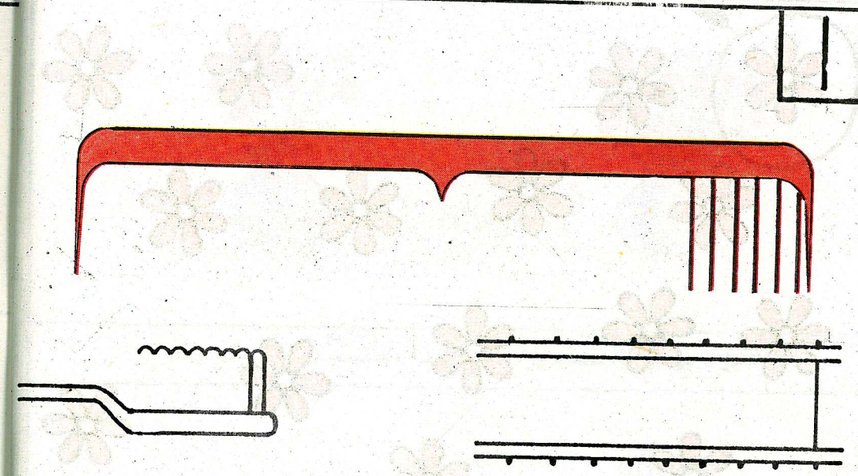

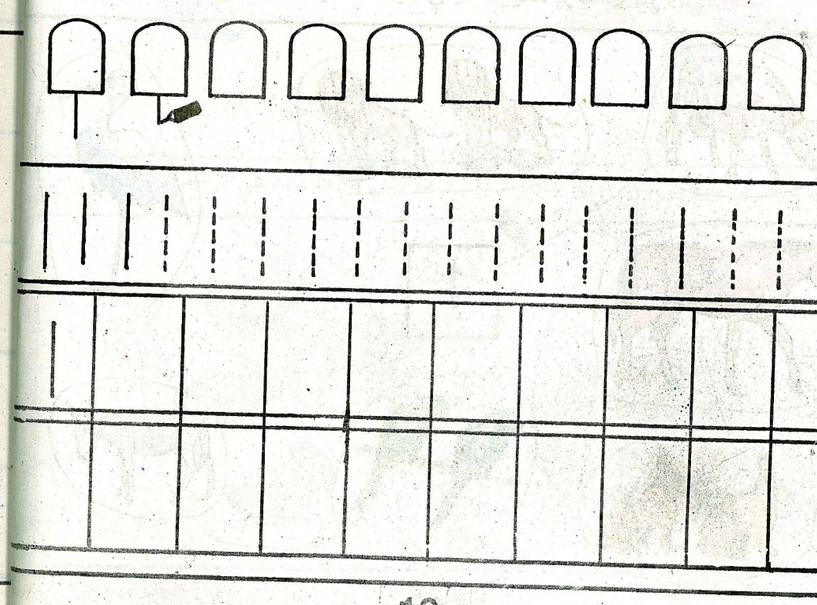

د دوو ببوزو (پرپرکو) نه دائره تاو کړئ!

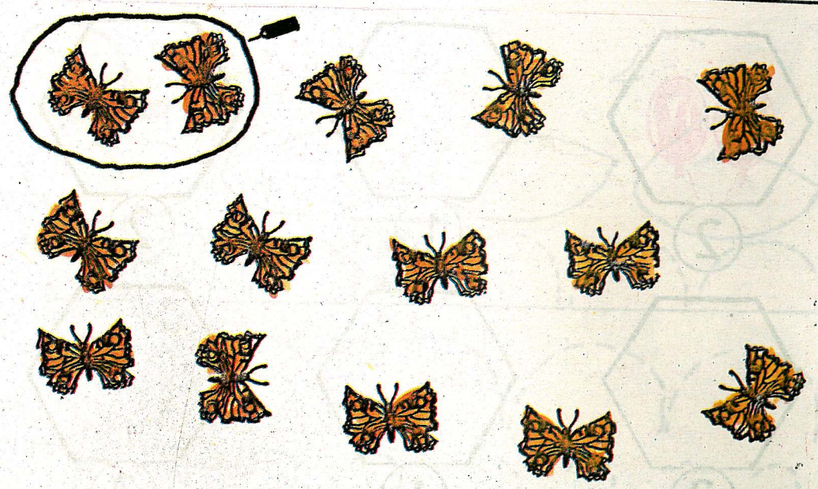

د دوو څیزونو ګروپ عدد سره یوځای کړئ!

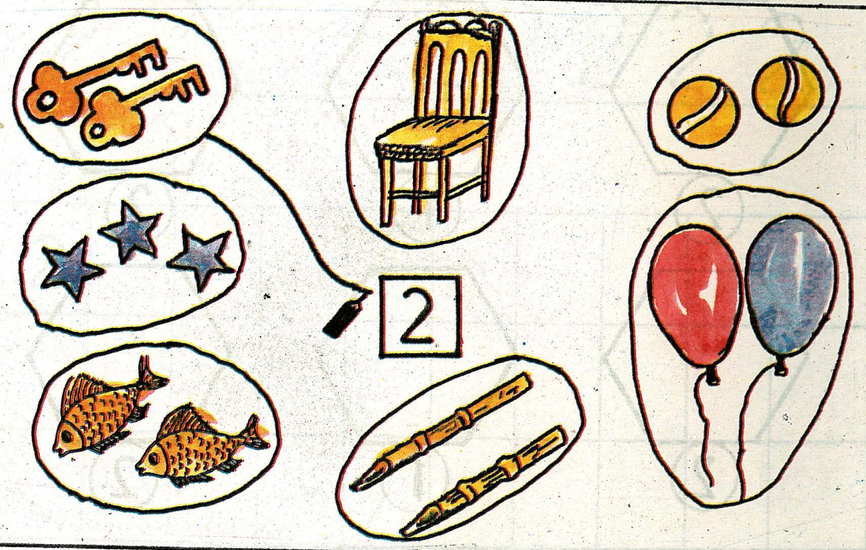

د ورکړے شوی عدد مطابق د پوکنړو تصویرونه جوړ کړئ

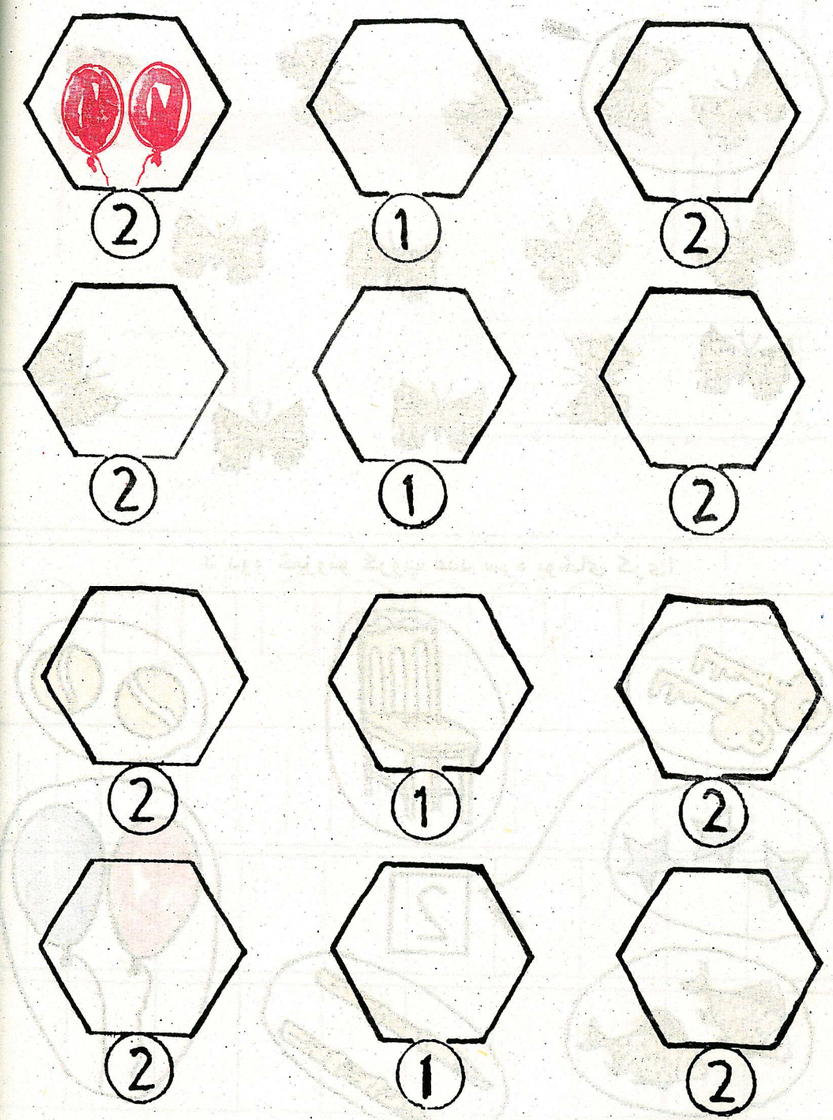

نقطې خپلو کښې یو ځائې کړئ او عدد مکمل کړئ

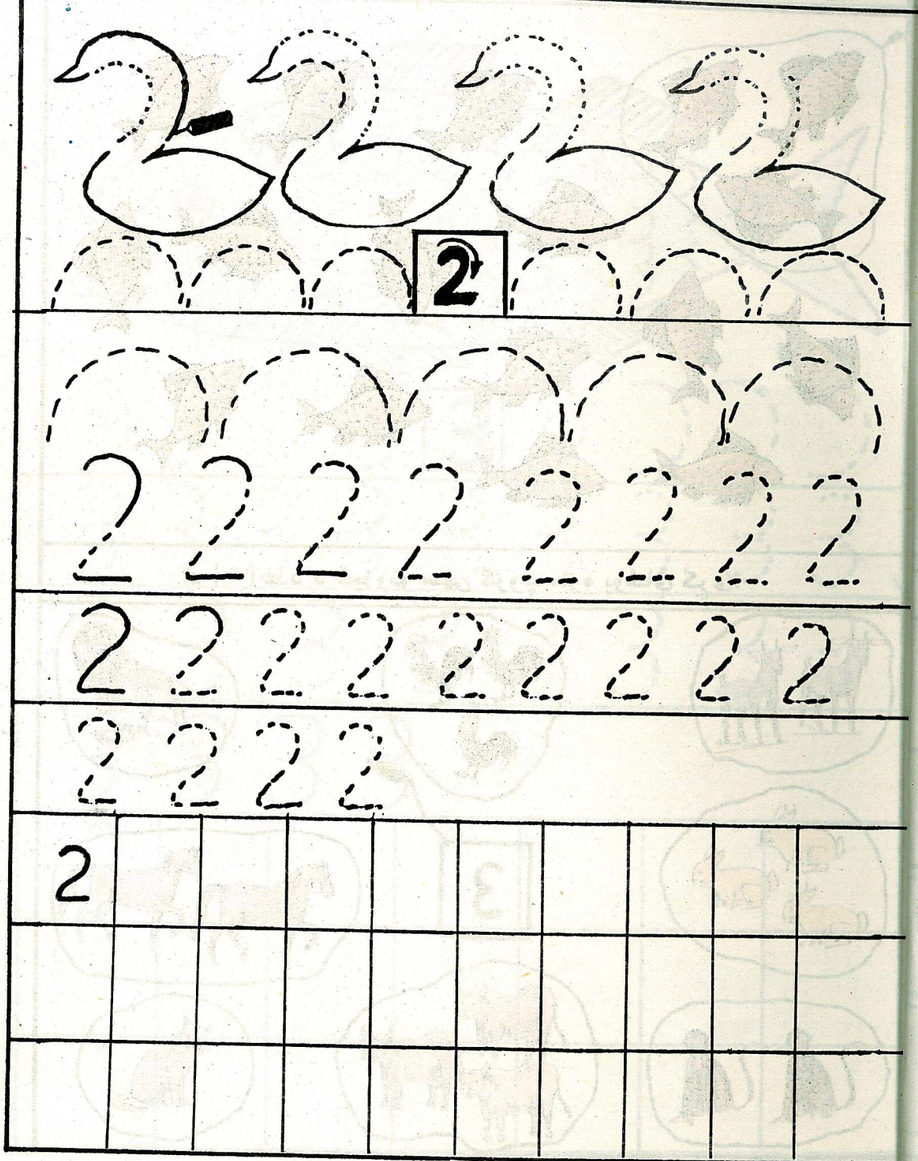
2
2
2

د درپوو درپوو څیزونو نه دائره تاو کړئ!

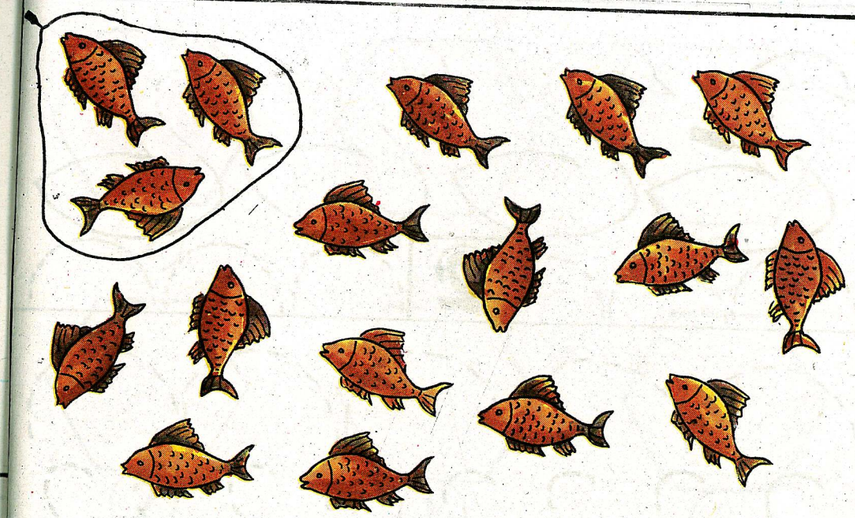

د (3) عدد د څیزونو سهی ګروپ سره یوځائې کړئ!

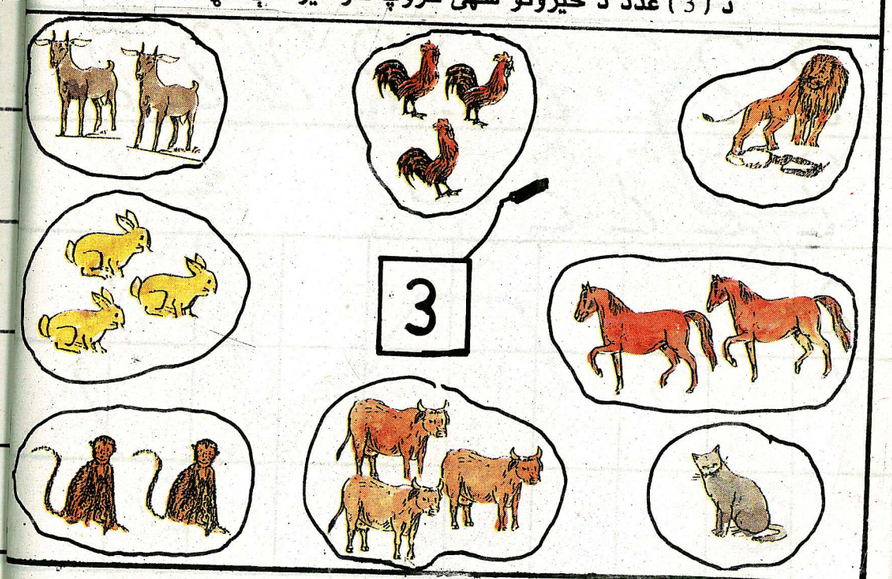

نقطې یوځائې کړئ او عدد مکمل کړئ!

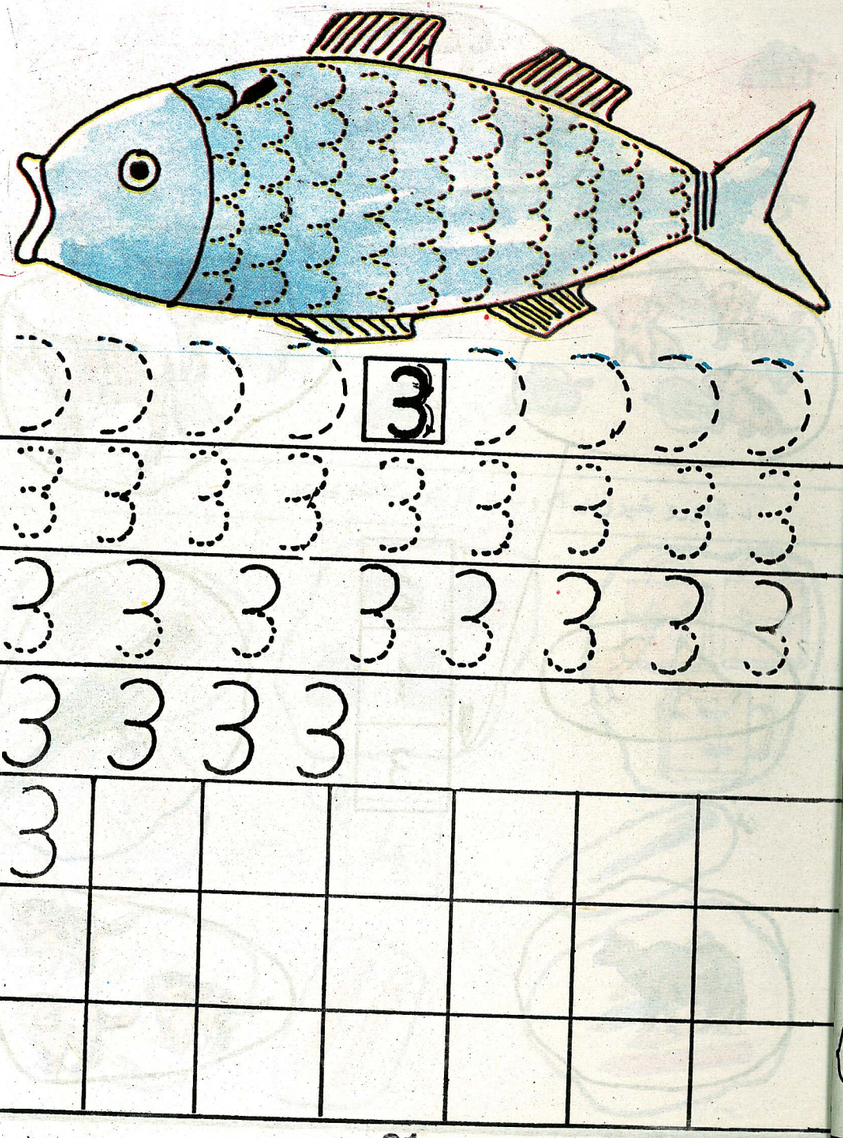

هر گروپ سهی عدد سره یوځائې کړئ!

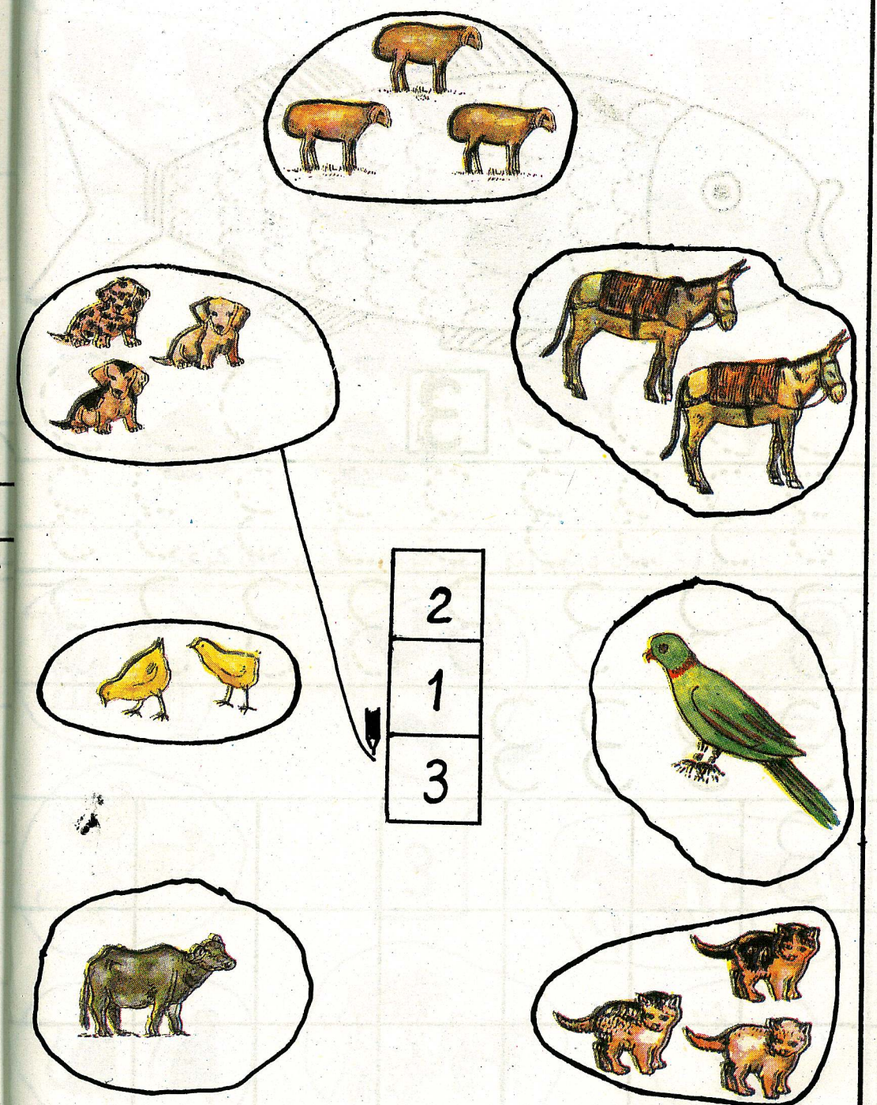

دځلورو پاڼړو نه دائره تاو کړئ!

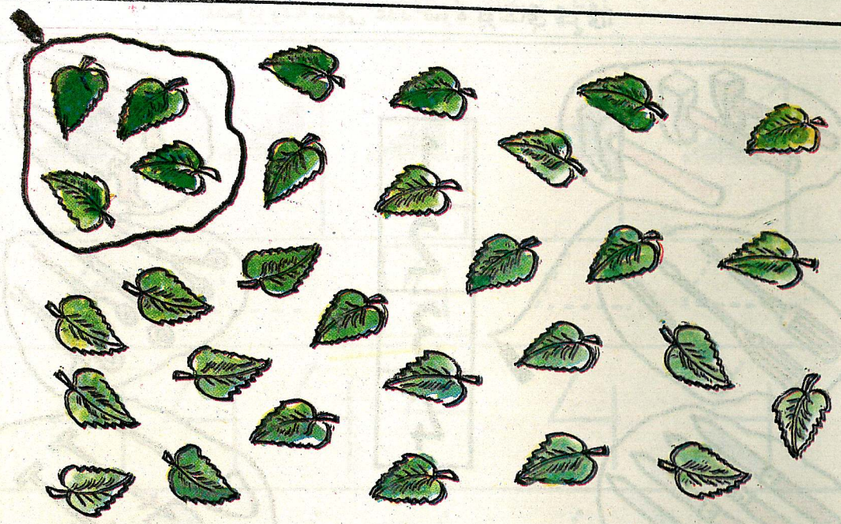

د ځلورو څیزونو ګروپ د ورکړے شوی عدد سره یوځائې کړئ!

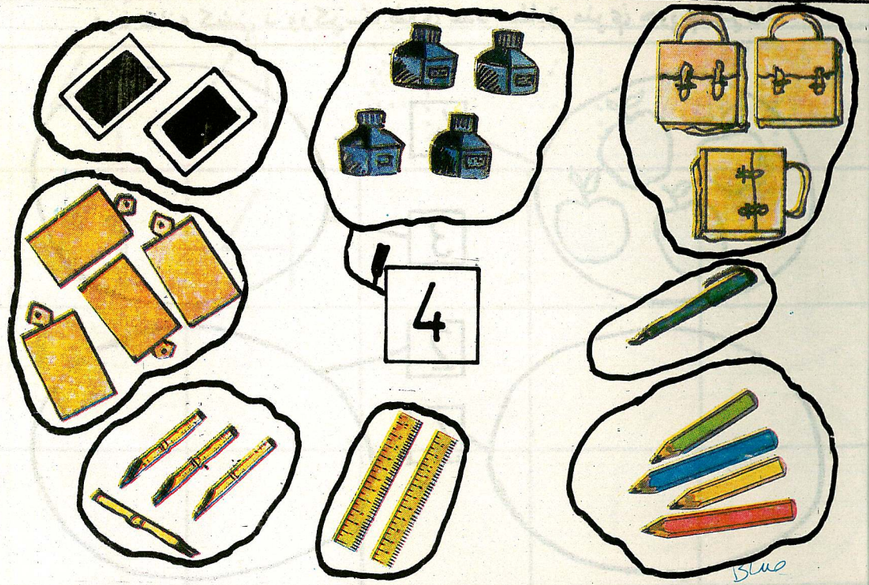

تصویرونه سهی عدد سره یوځائې کړئ!

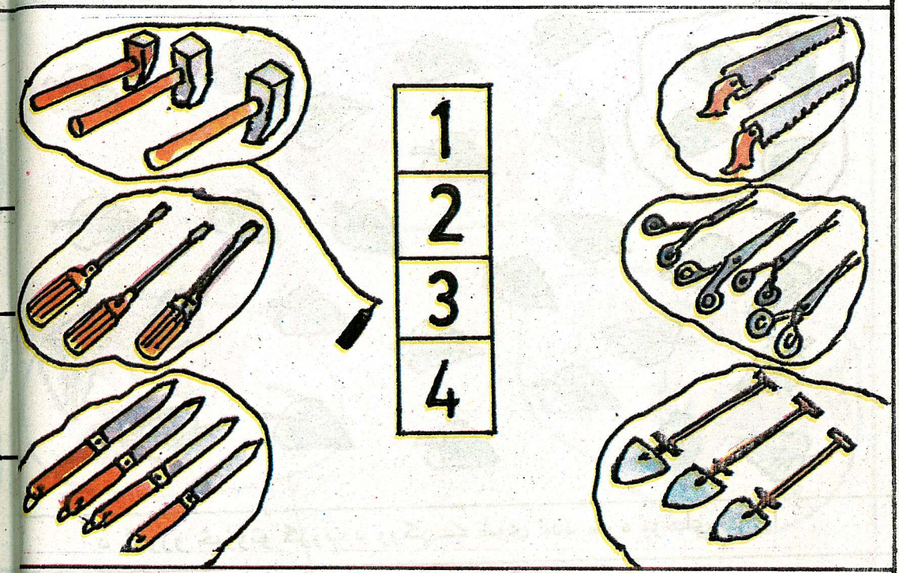

هره خانه کښې د ورکړے شوی عدد مطابق منړې جوړې کړئ!

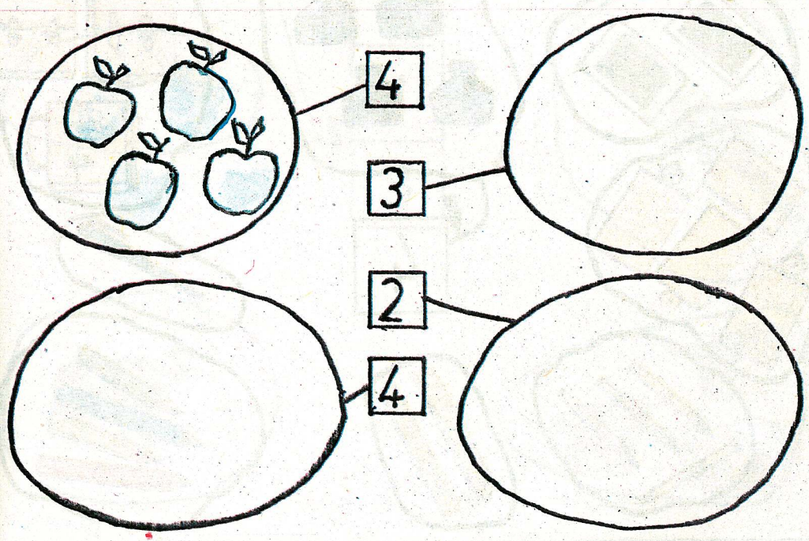

نقطې یوځائې کړئ او عدد مکمل کړئ!

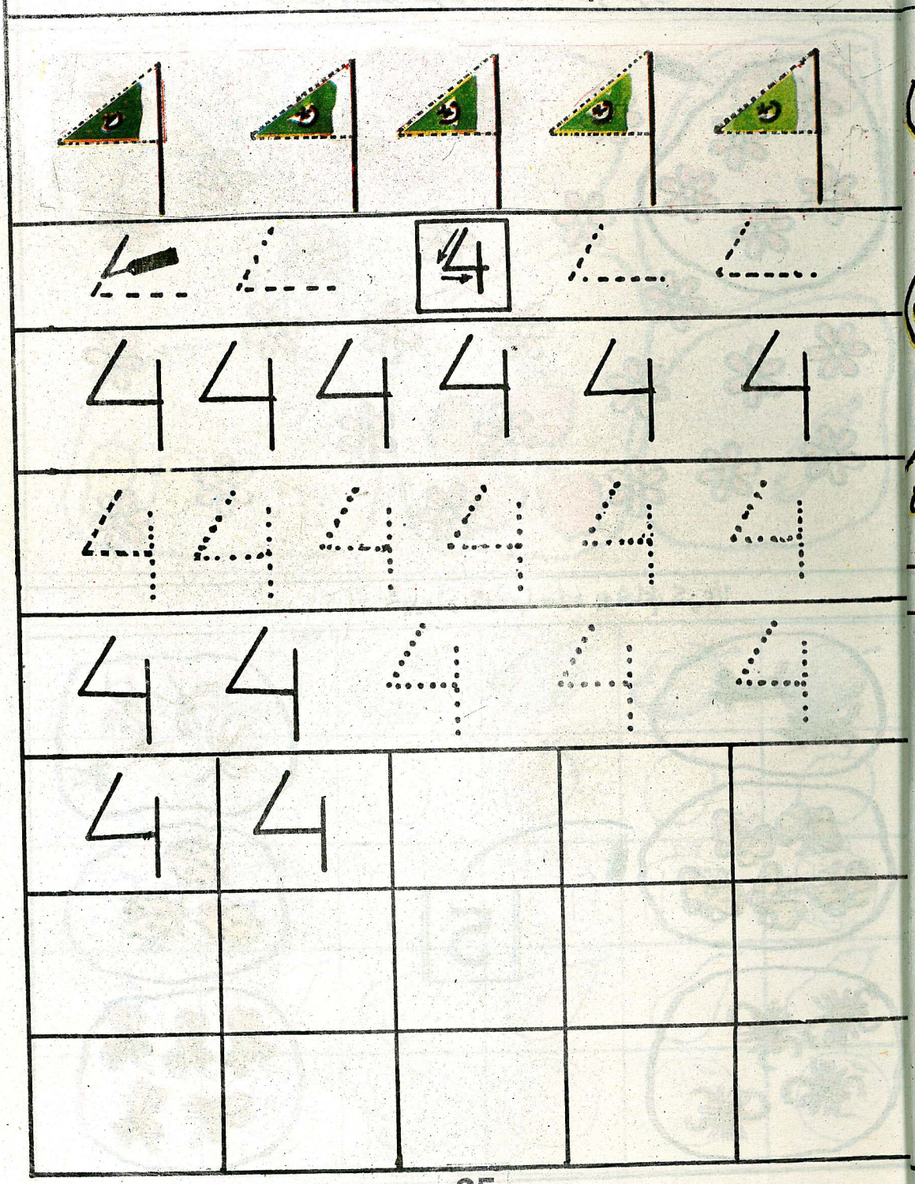

پینځو پینځو ګلونو نه دائره تاؤ کړئ!

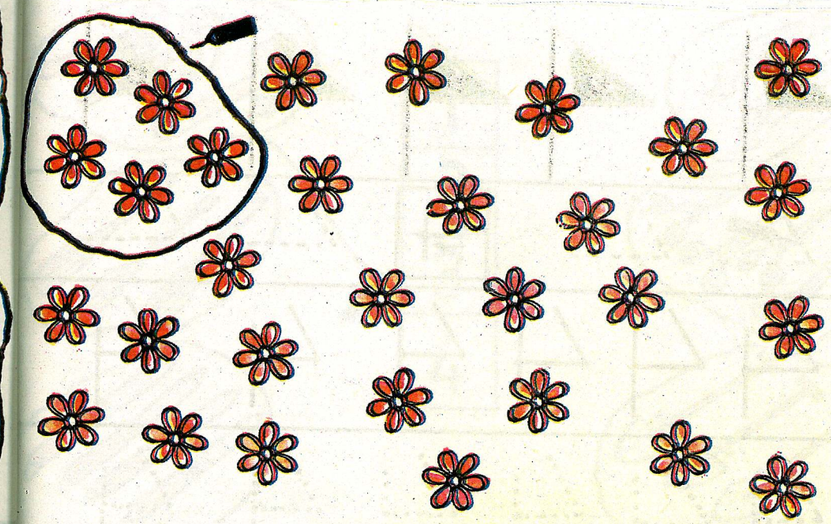

عدد (5) د څیزونو ګروپ سره یوځائې کړئ!

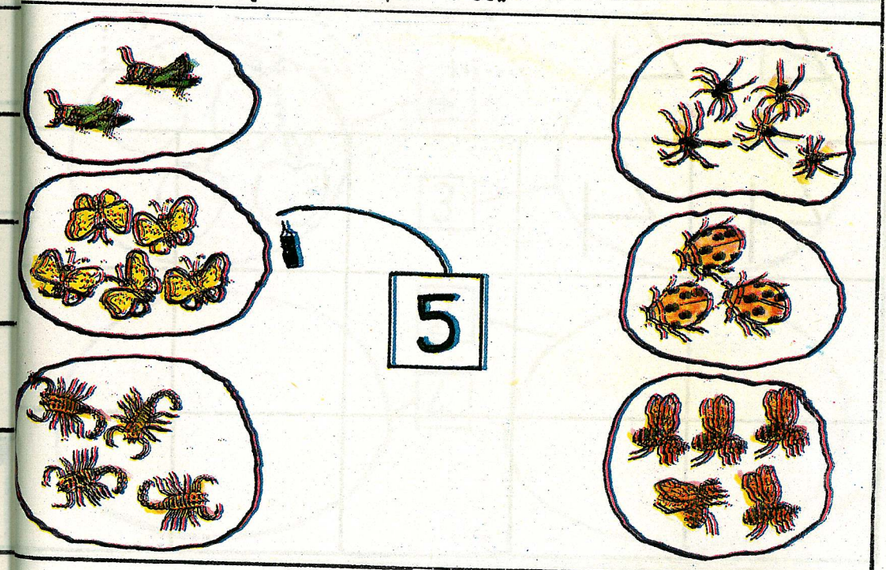

هر ګروپ کښې د عدد مطابق څیزونه مکمل کړئ!

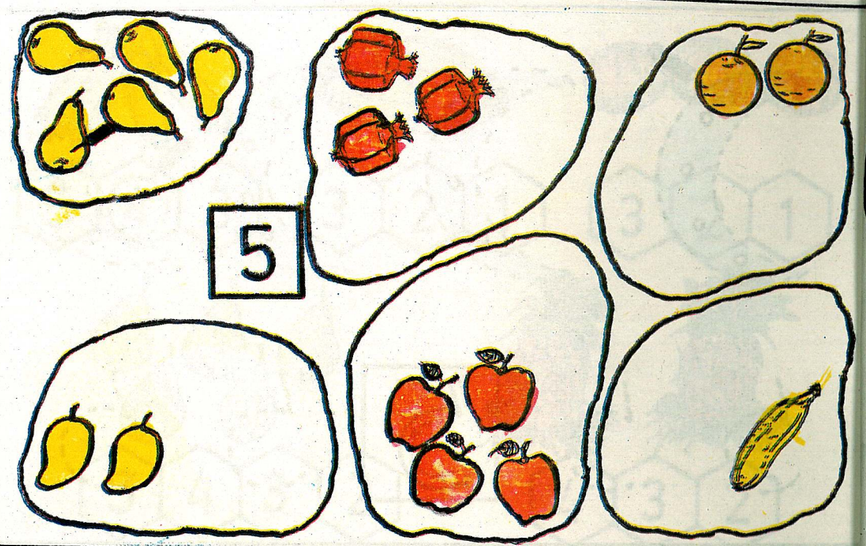

د عدد مطابق څیزونه رنګ کړئ!

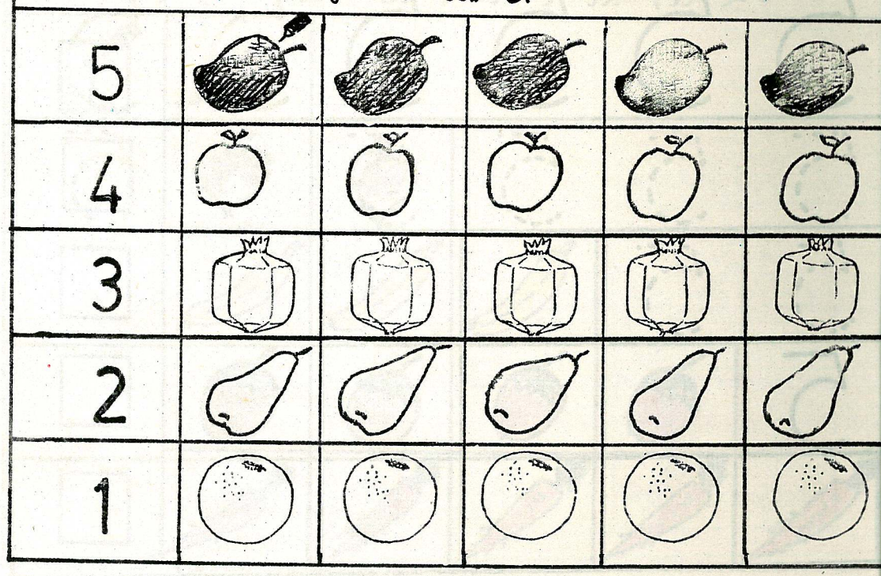

نقطې یوځائې کړئ، شکلونه او عددونه مکمل کړئ!

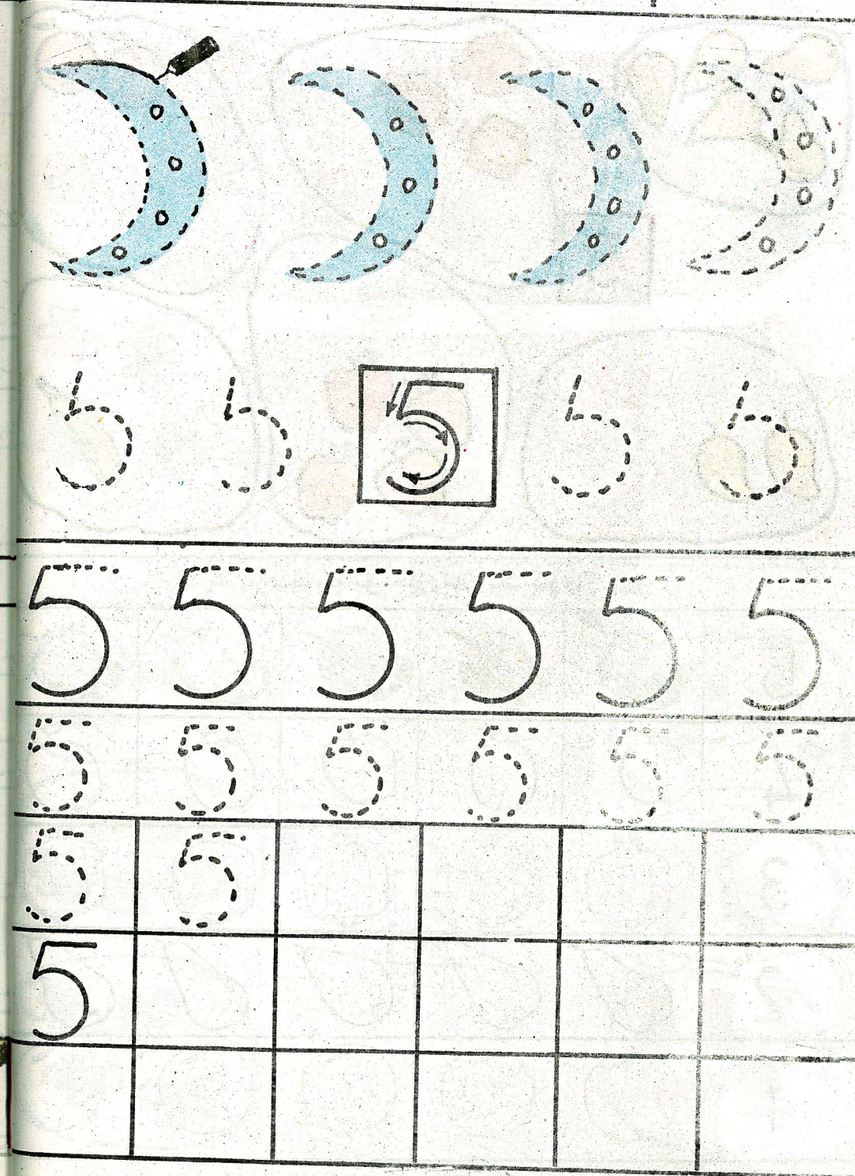

خیزونه وشمارئ او سهی عدد نه دائره تاؤ کړئ!

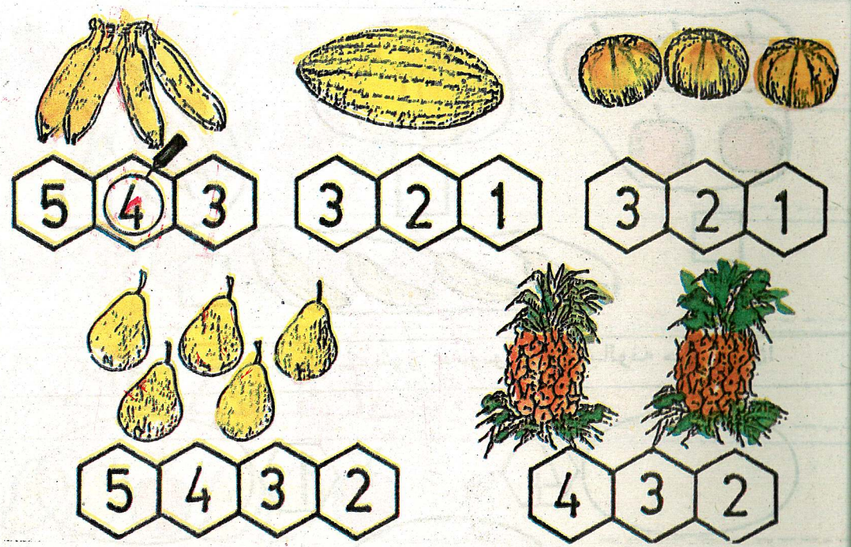

د هر گروپ خیزونه وشمارئ او سهی عدد ورته مخامخ ولیکئ!

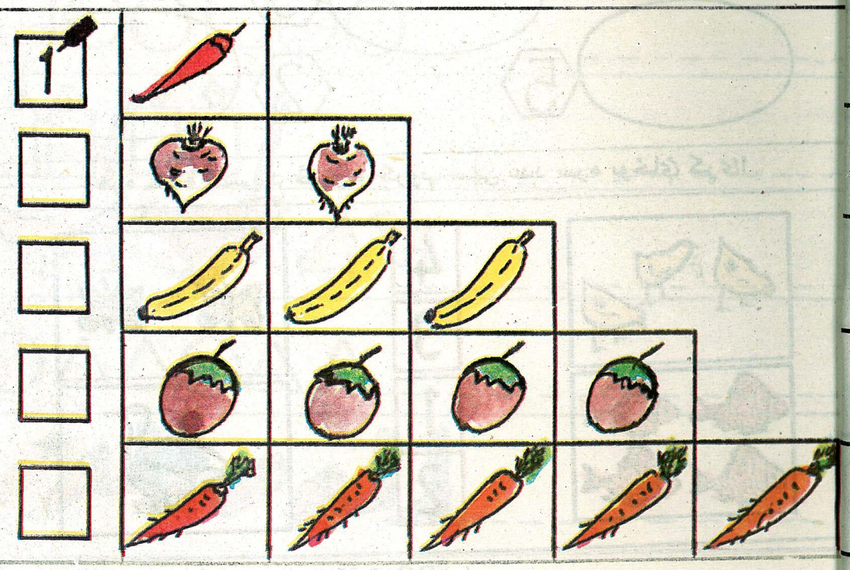

څیزونه وشمارئ او سهی عدد ولیکئ!

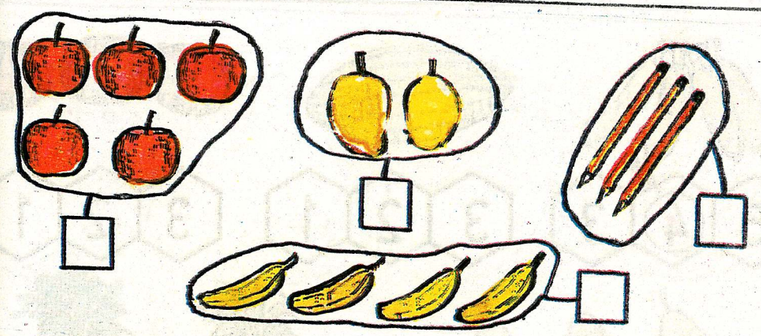

هره خانه کښې د ورکړے شوو عددونو مطابق بالونه جوړ کړئ!

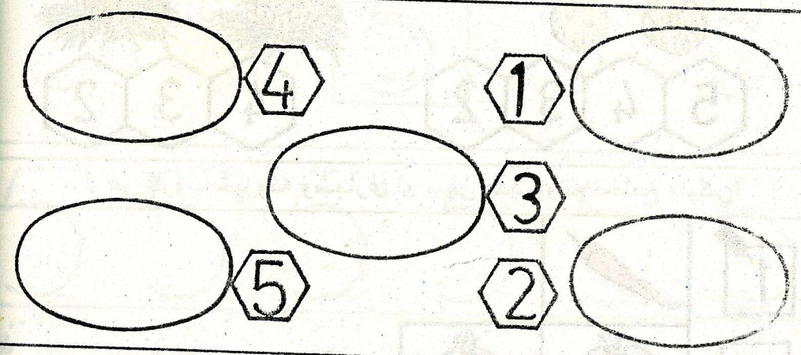

هره خانه کښې د څیزونو ګروپ سهی عدد سره یوځائې کړئ!

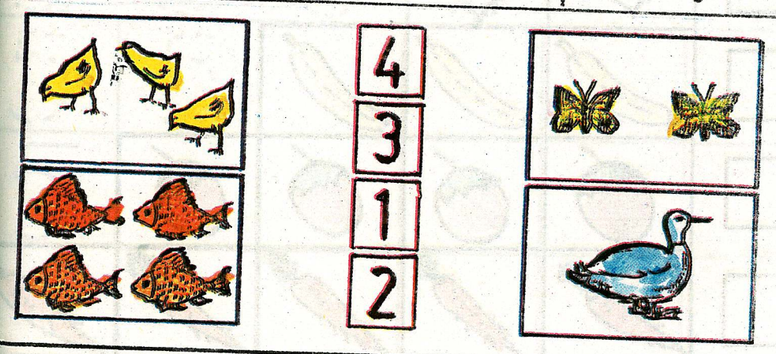

د ورکړے شوو نمونو مطابق شکلونه جوړکړئ!

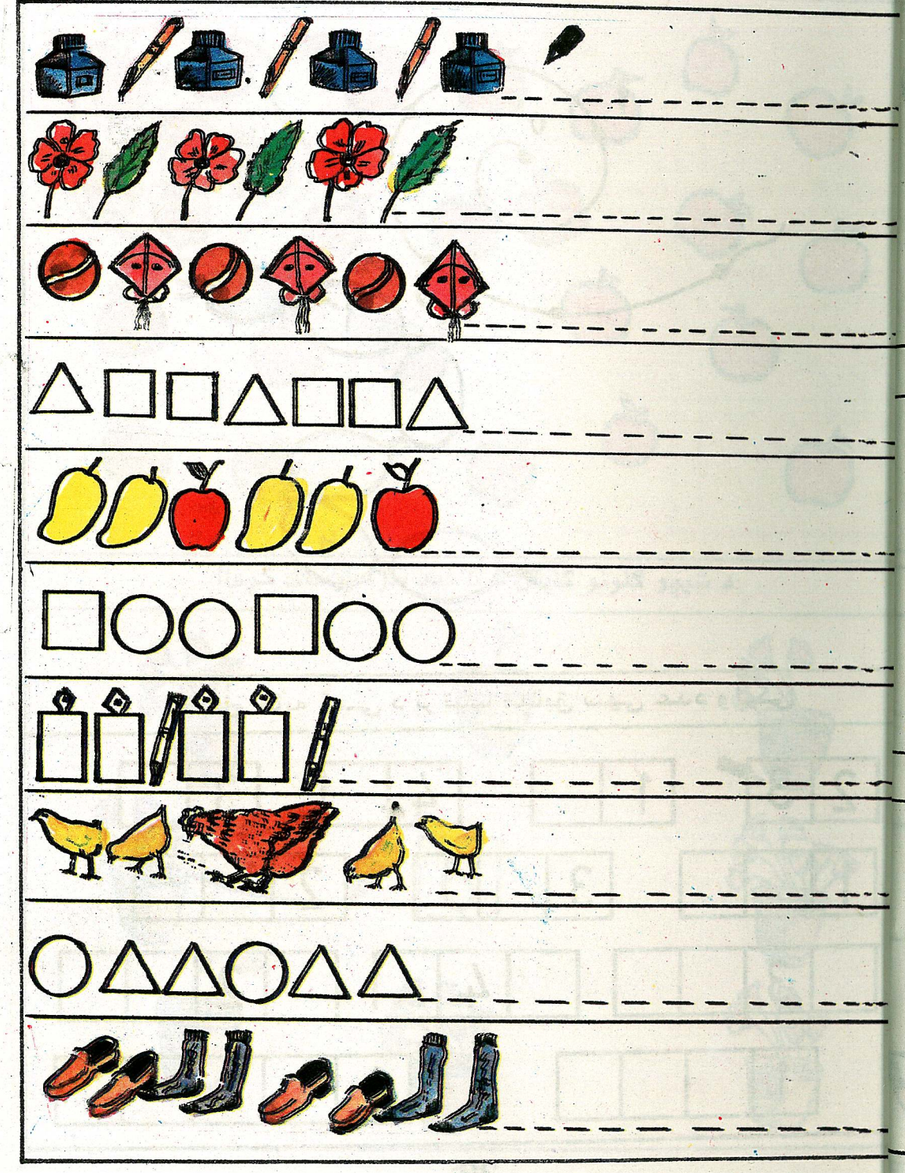

عددونه په ترتیب ولیکئ!

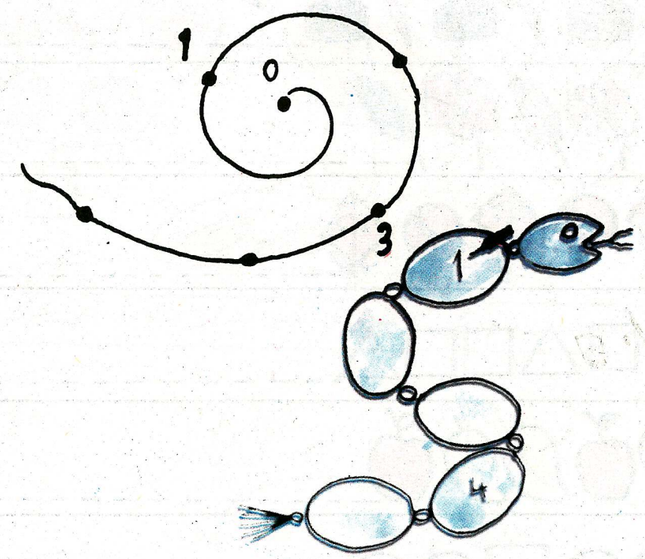

خالی خانه کښې د ترتیب مطابق سهی عدد ولیکئ.

2	3			1			4		3	
1				3			2			
	3				4			2		
1							1			

شپږو شپږو څیزونو نه دائره تاؤ کړئ!

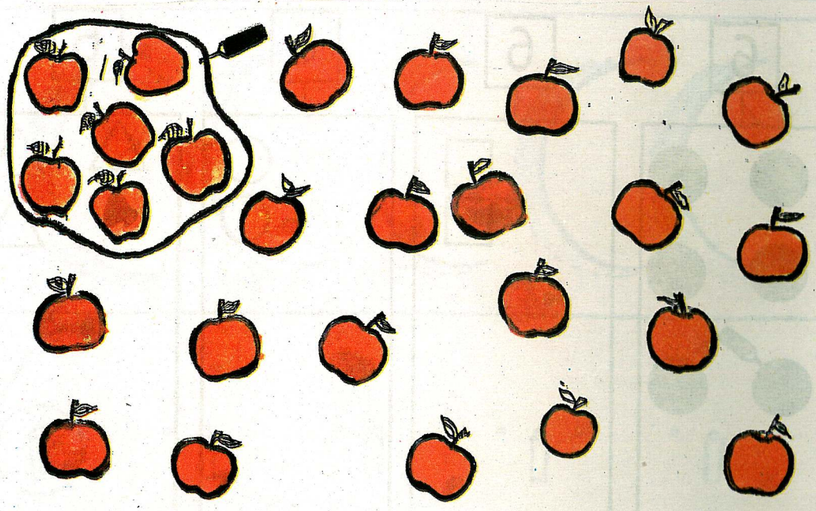

د شپږو ګلونو ګلدان د 6 عدد سره یوځائې کړئ!

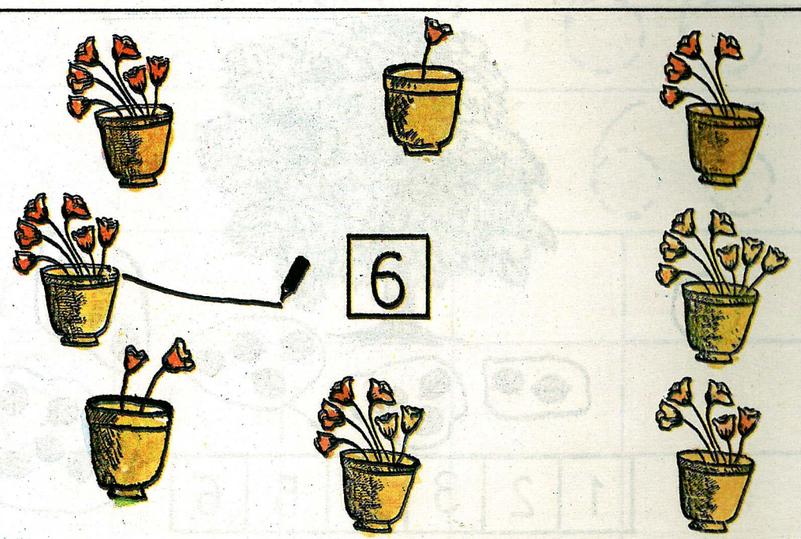

هره خانه کښې د عدد مطابق شکلونه پوره کړئ!

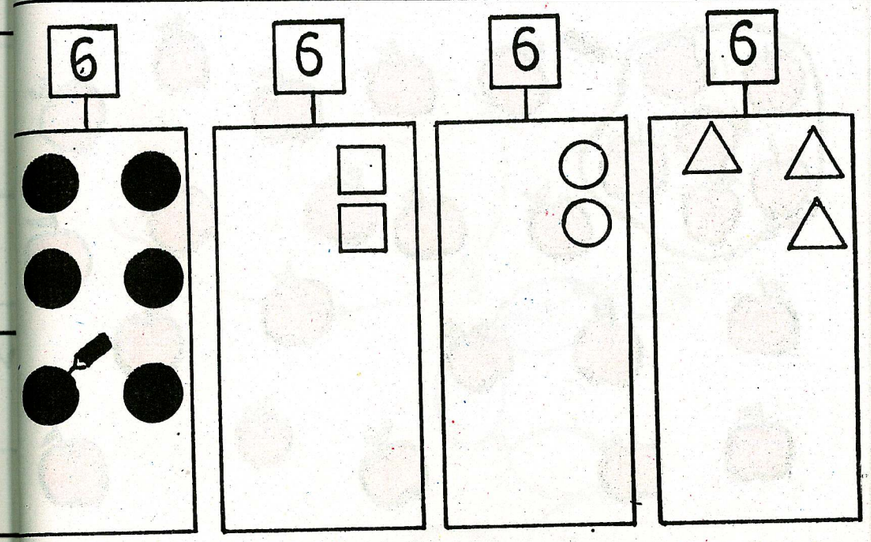

د هر ګروپ غوزان وشمارئ او عدد سره ئې یوځای کړئ!

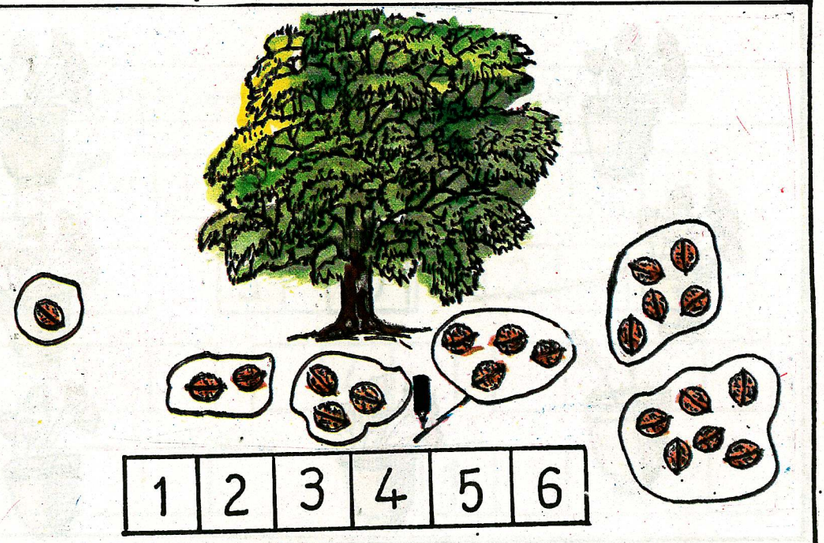

نقطې یوځای کړئ، شکلونه او عدد مکمل کړئ!

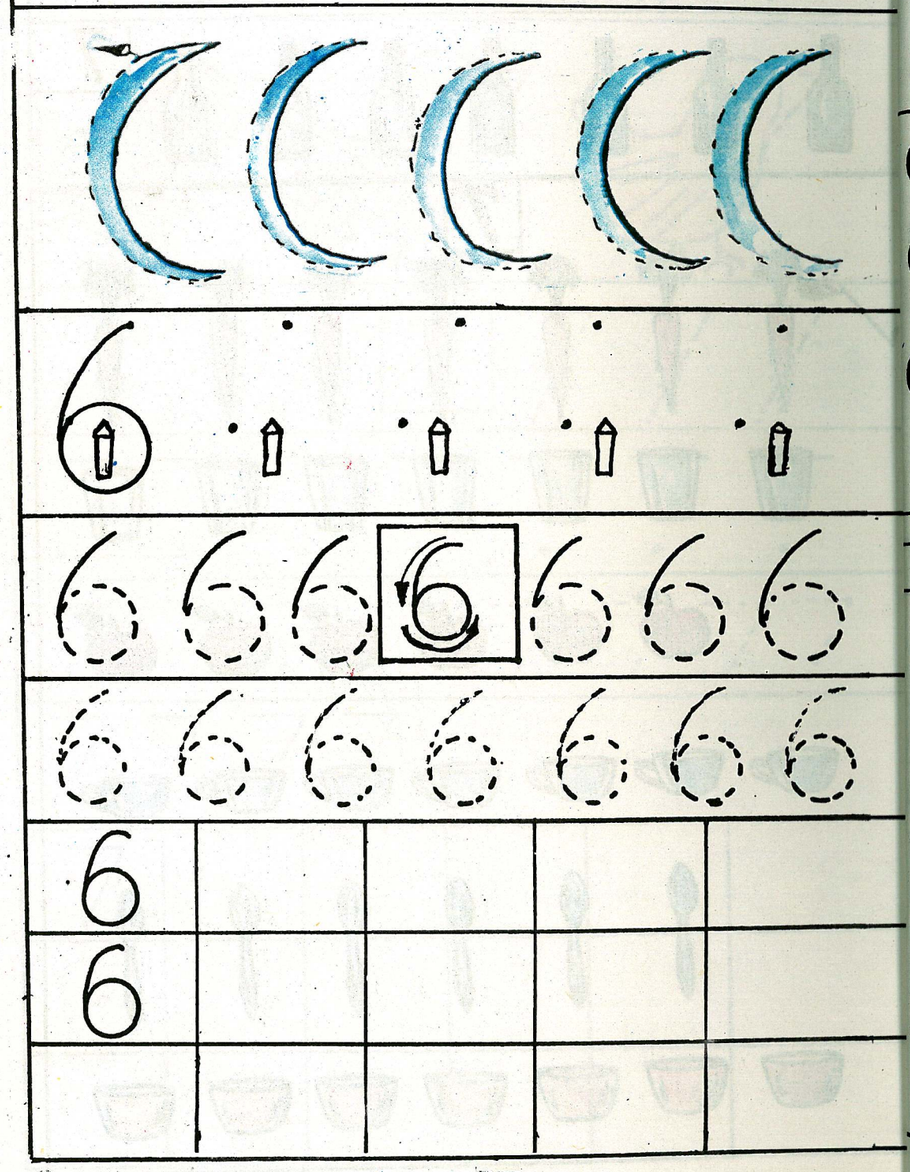

د یوشان اووهٔ څیزونو قطار ته مخامخ دا نخښه (✓) وکړئ!

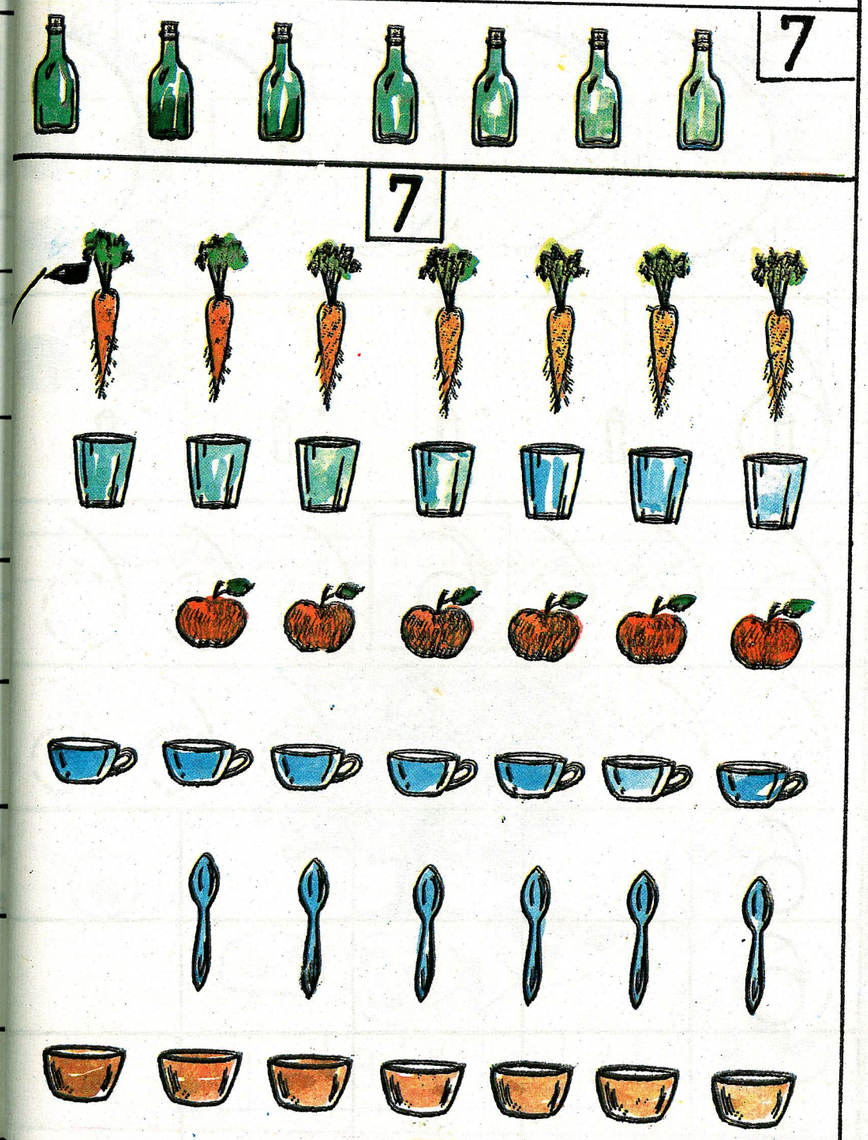

نقطې یوځائې کړئ، شکلونه او عدد مکمل کړئ!

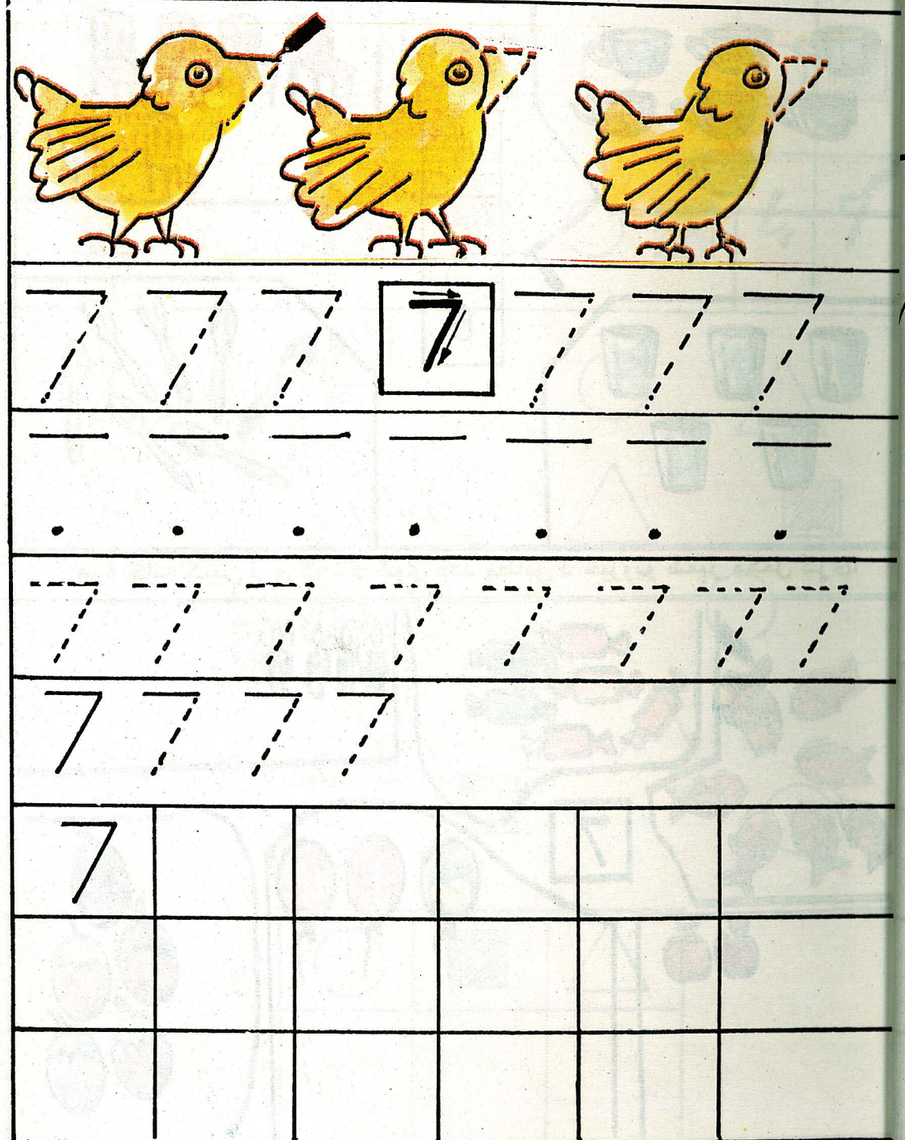

هره خانه کښې د ورکړے شوو څیزونو ګروپ سهی عدد سره یوځای کړئ!

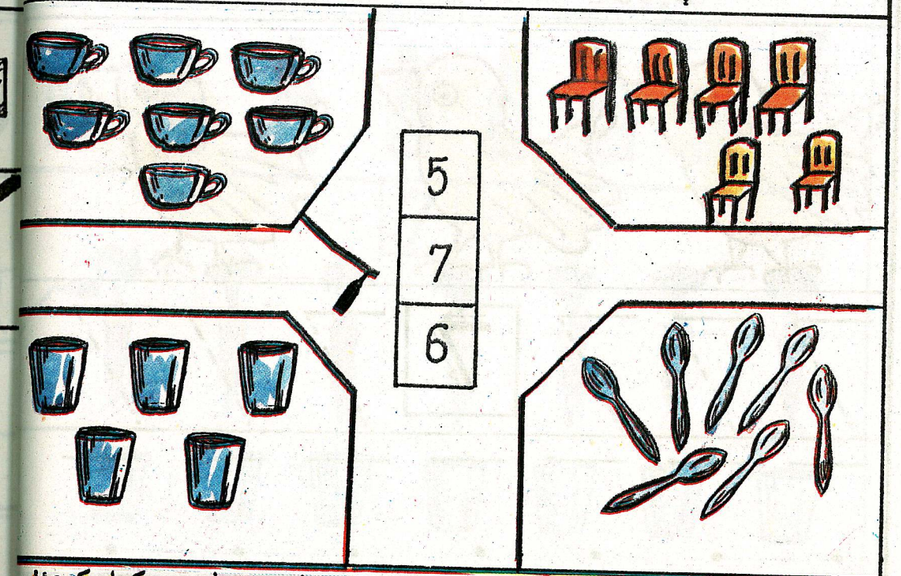

هره خانه کښې د ورکړے شوی عدد مطابق د څیزونو شمېر مکمل کړئ!

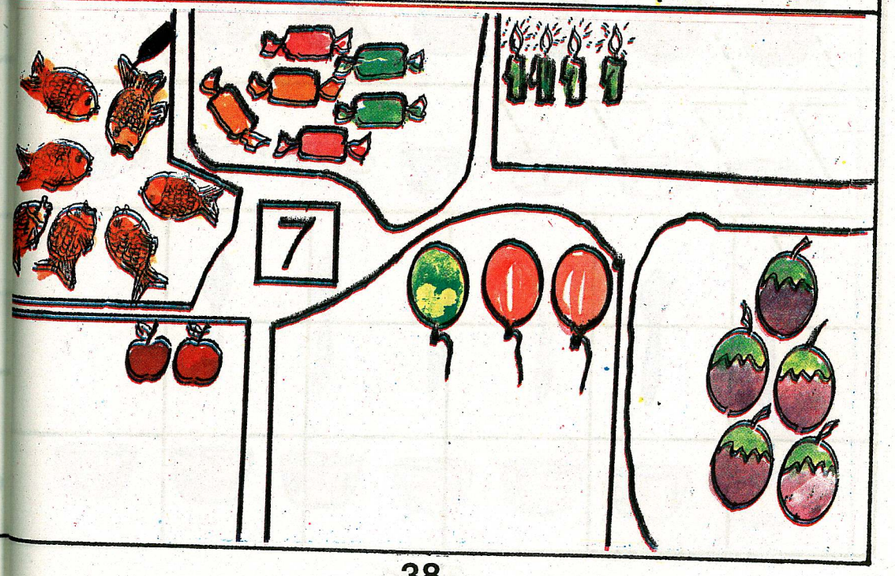

شکلونه وشمارئ او هره خانه کښې ئې عدد ولیکئ!

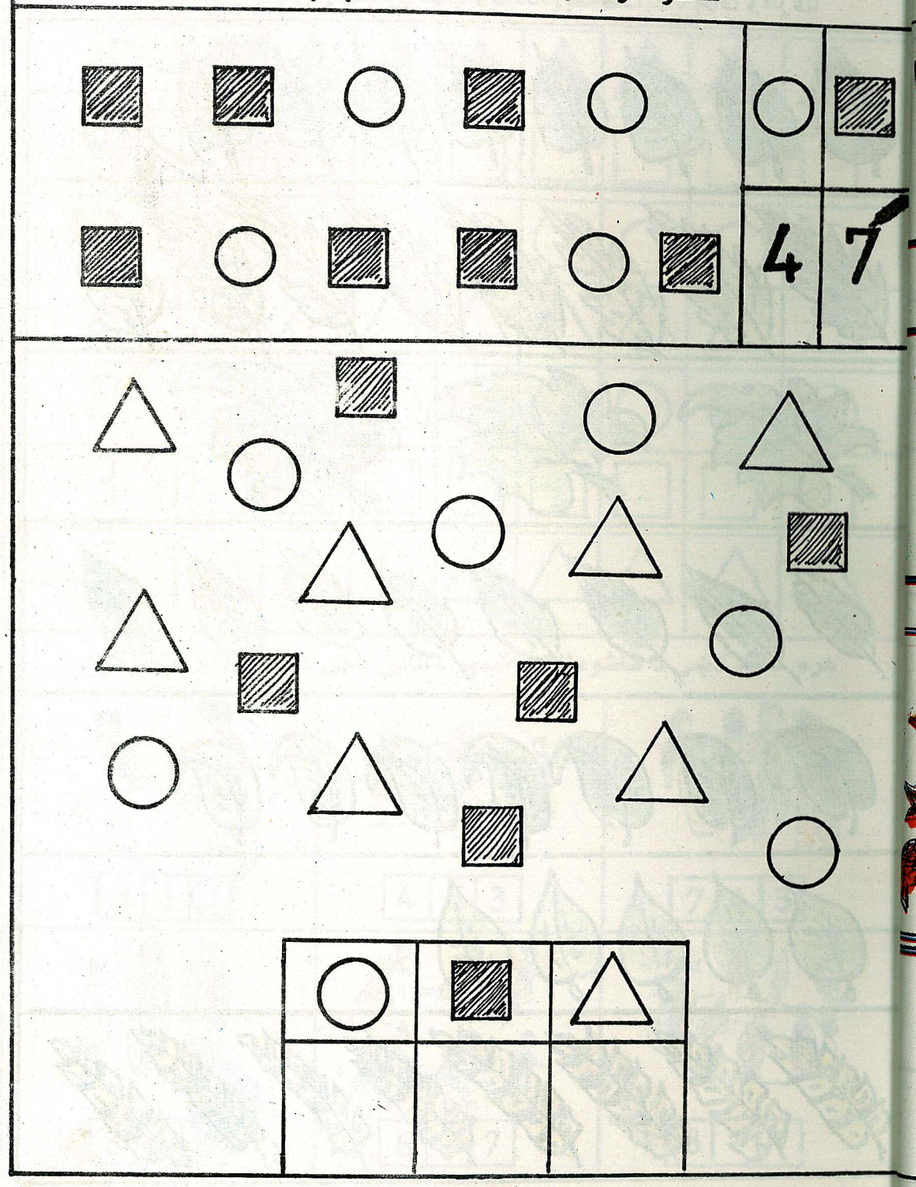

کوم قطار کښې چې اتۀ پاڼې وی ، دا نخښه (✓) پرې وکړئ!

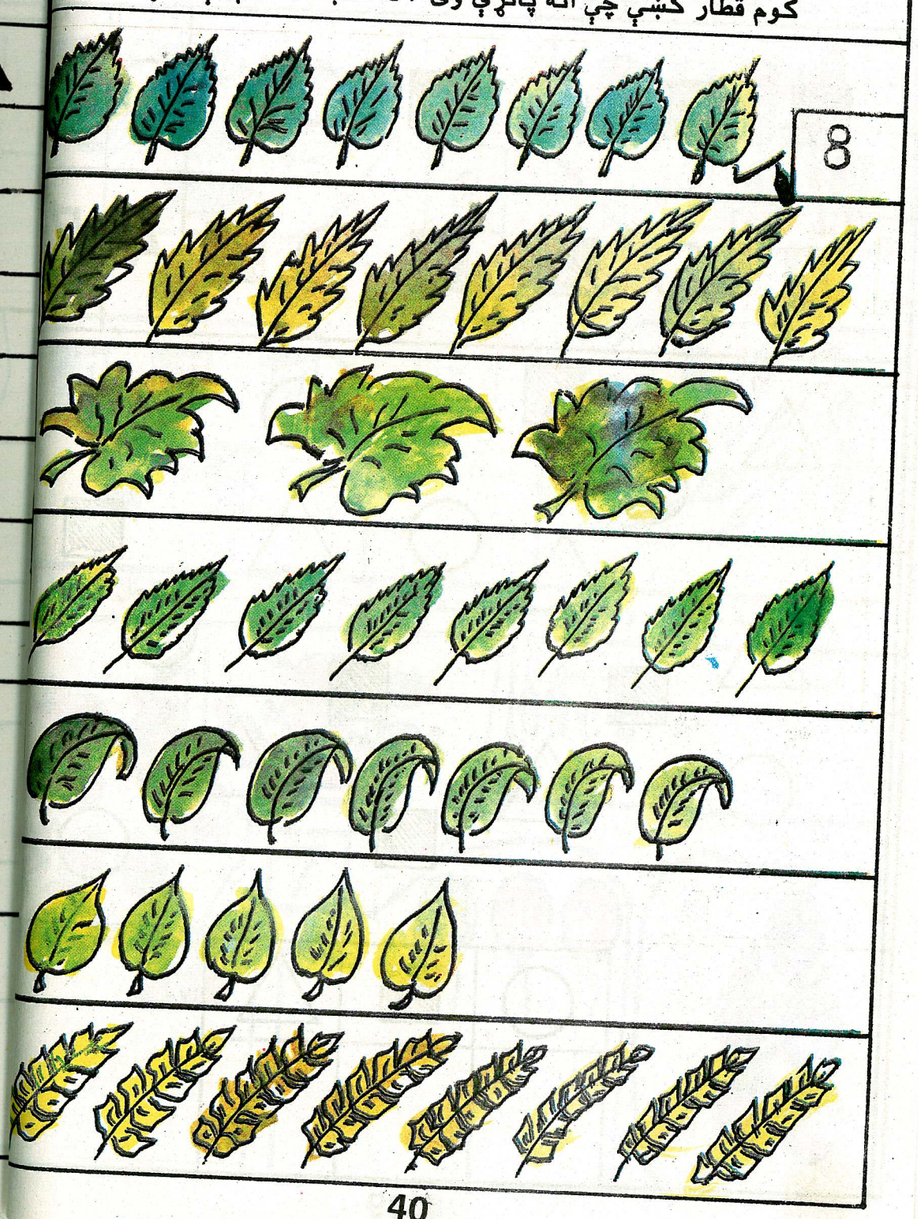

د وزکړے شوو عددونو مطابق شکلونه تور کړئ!

8	▲	▲	▲	▲	▲	▲	▲	▲
5	□	□	□	□	□	□	□	□
7	○	○	○	○	○	○	○	○
4	△	△	△	△	△	△	△	△
8	○	○	○	○	○	○	○	○
3	□	□	□	□	□	□	□	□
6	△	△	△	△	△	△	△	△

هره خانه کښې د ماشومانو د شمېر مطابق سهی عدد نه دائره تاؤ کړئ!

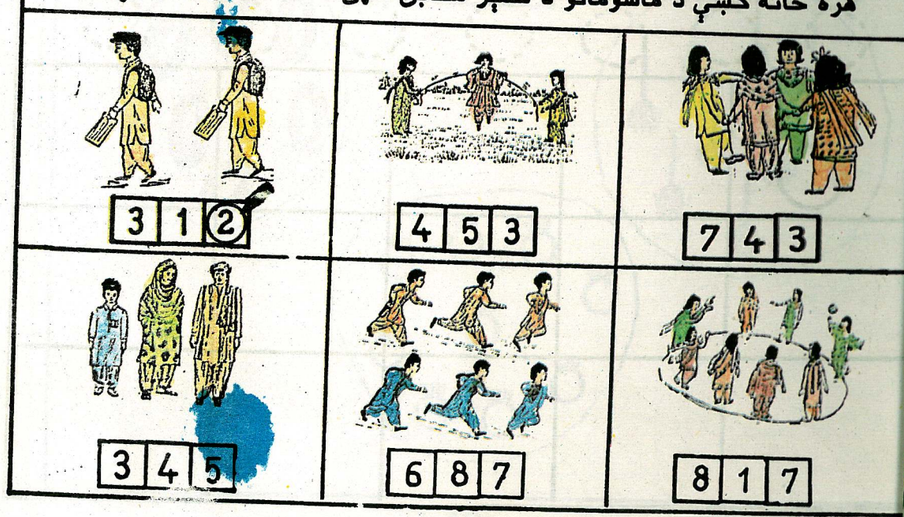

نقطې یوځائې کړئ، شکلونه او عدد مکمل کړئ!

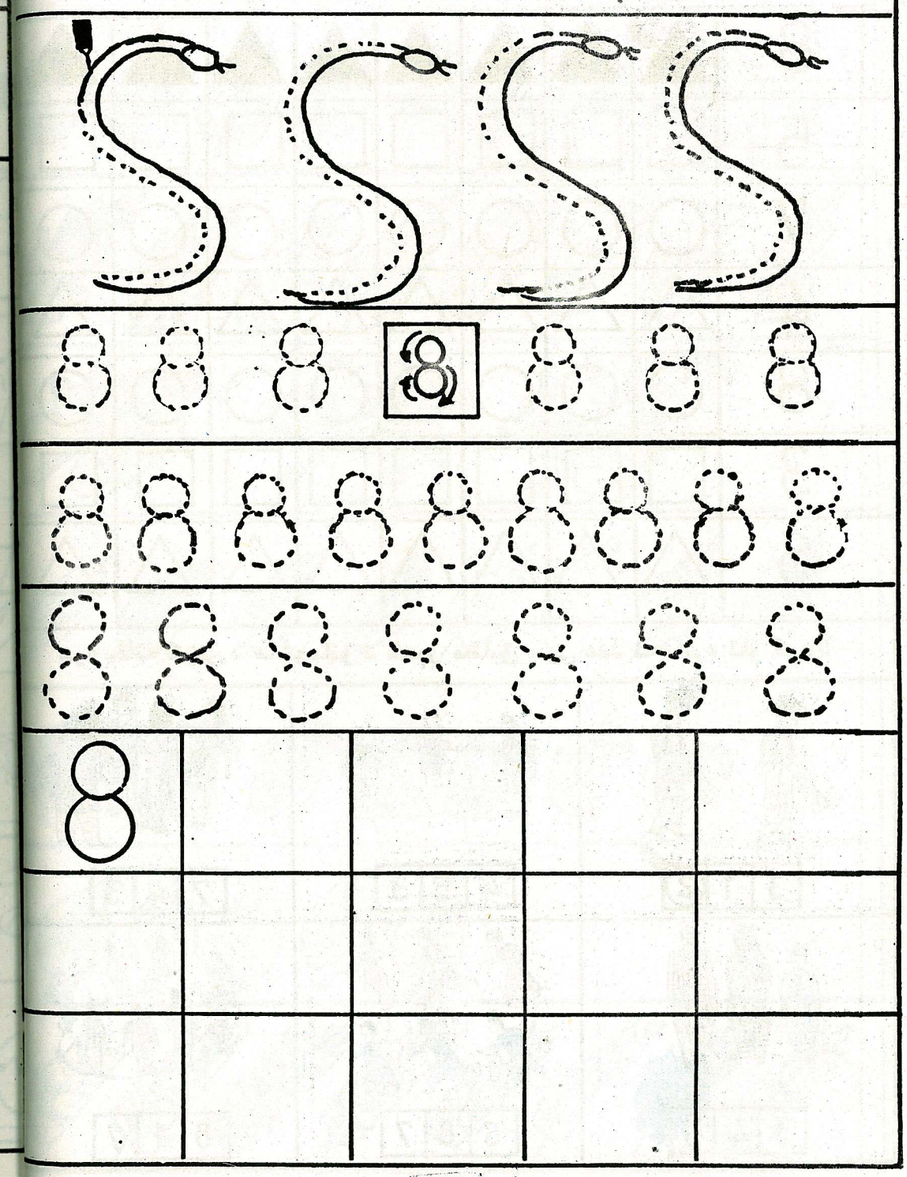

د نهو څیزونو ګروپ باندې دا نخښه (✓) وکړئ!

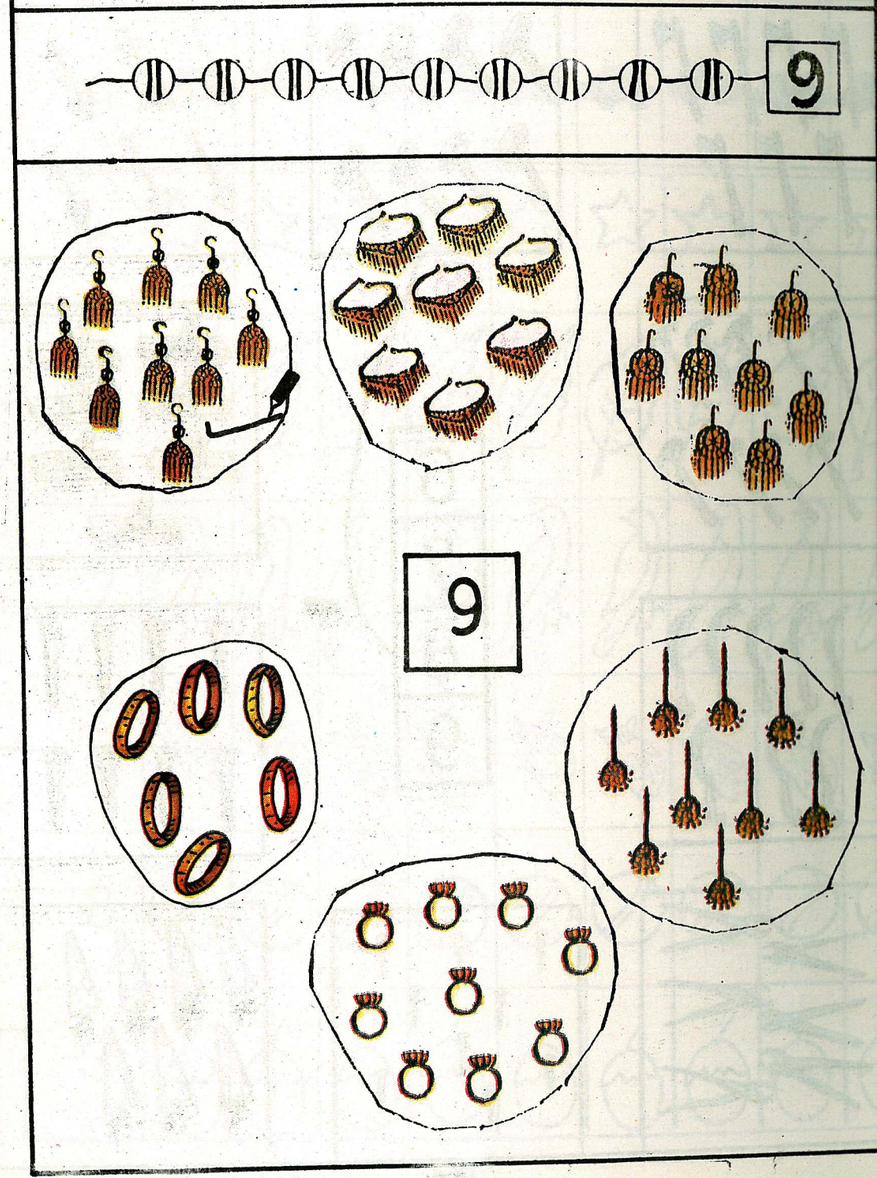

د څیزونو ګروپ سهی عدد سره یوځائې کړئ!

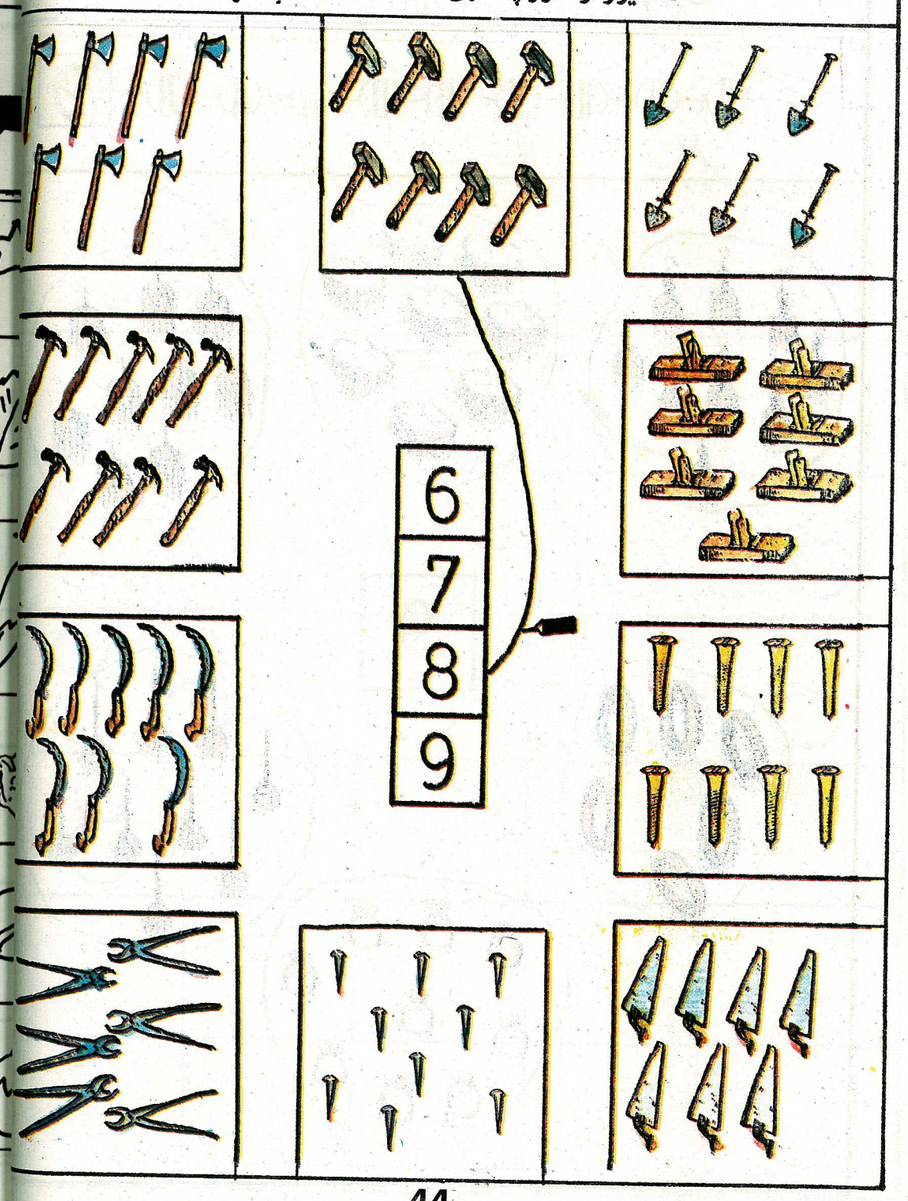

هر قطار کښې د ورکړے شوی عدد مطابق څیزونه تور کړئ!

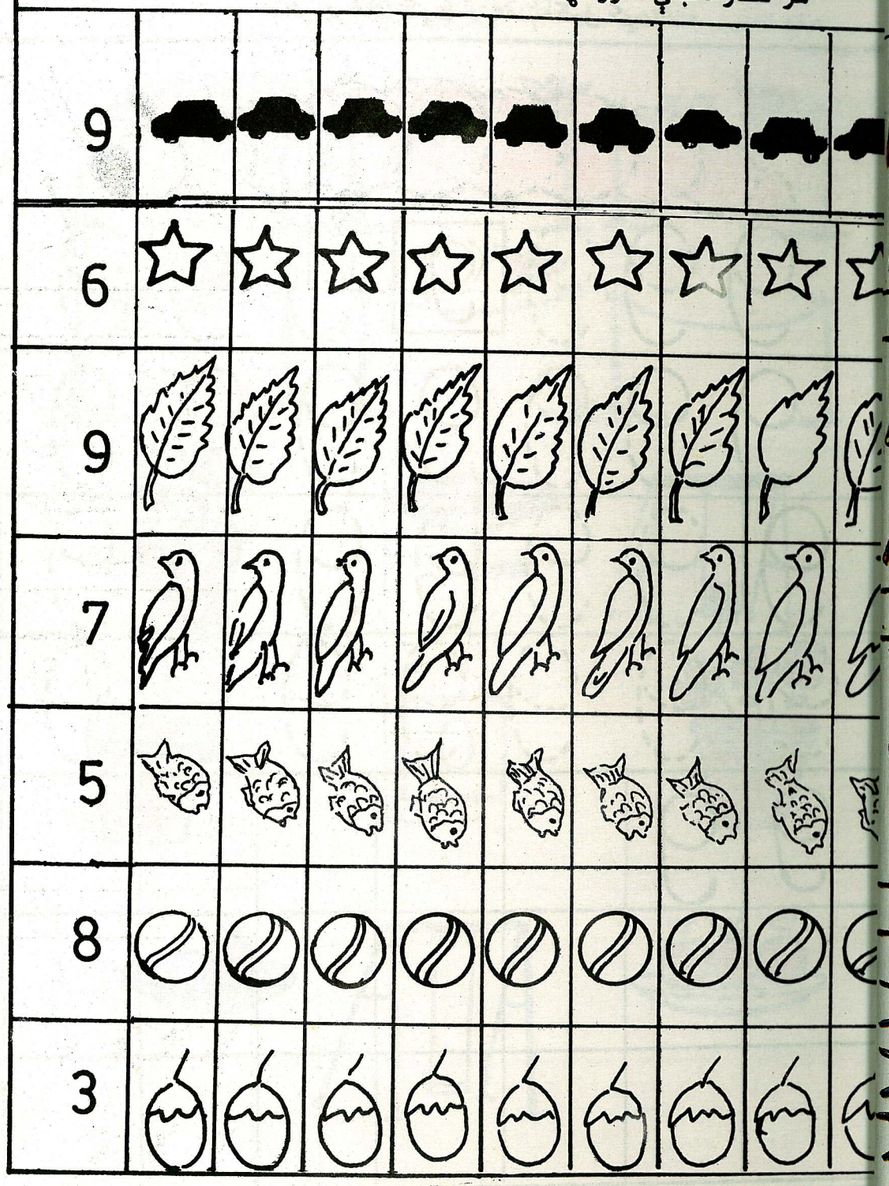

نقطې یوځائې کړئ او عدد مکمل کړئ!

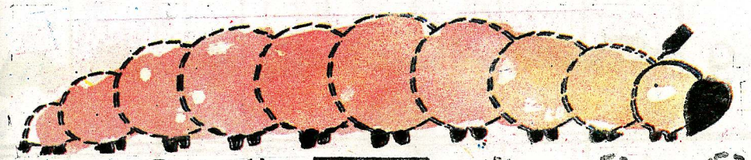

9	9	9	9	9	9	9
9	9	9	9	9	9	9
9	9	9	9	9	9	9
9	9	9	9	9	9	9
9	9					

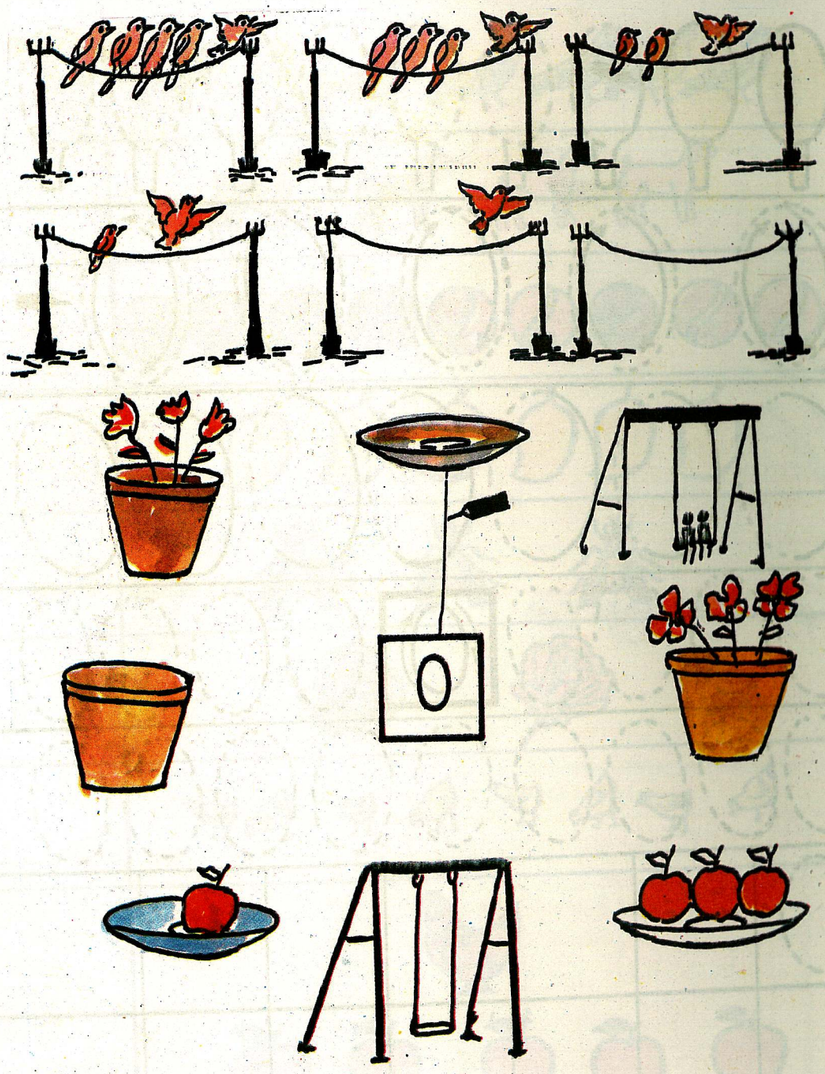

هغه تصویر عدد سره یوځائې کړئ چې صورت حال ئې د عدد مطابق وی!

نقطې یوځایې کړئ او عدد مکمل کړئ!

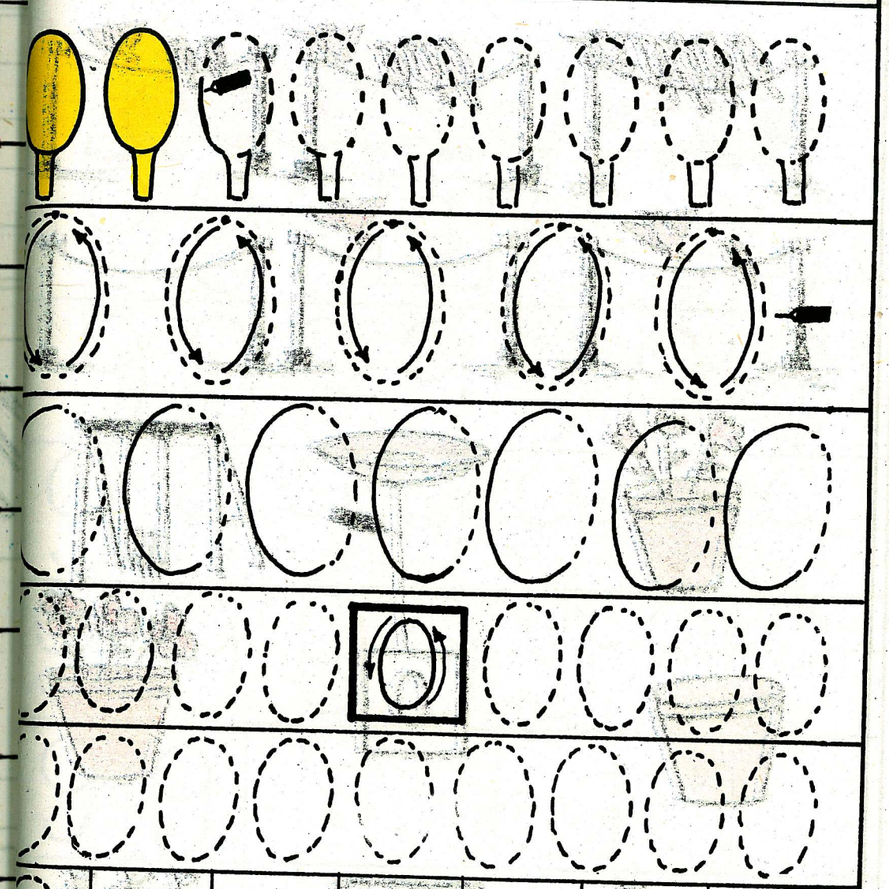

د هر گروپ تصویرونه وشمارئ او ورته مخامخ خانه کښې ئې تعداد ولیکئ!

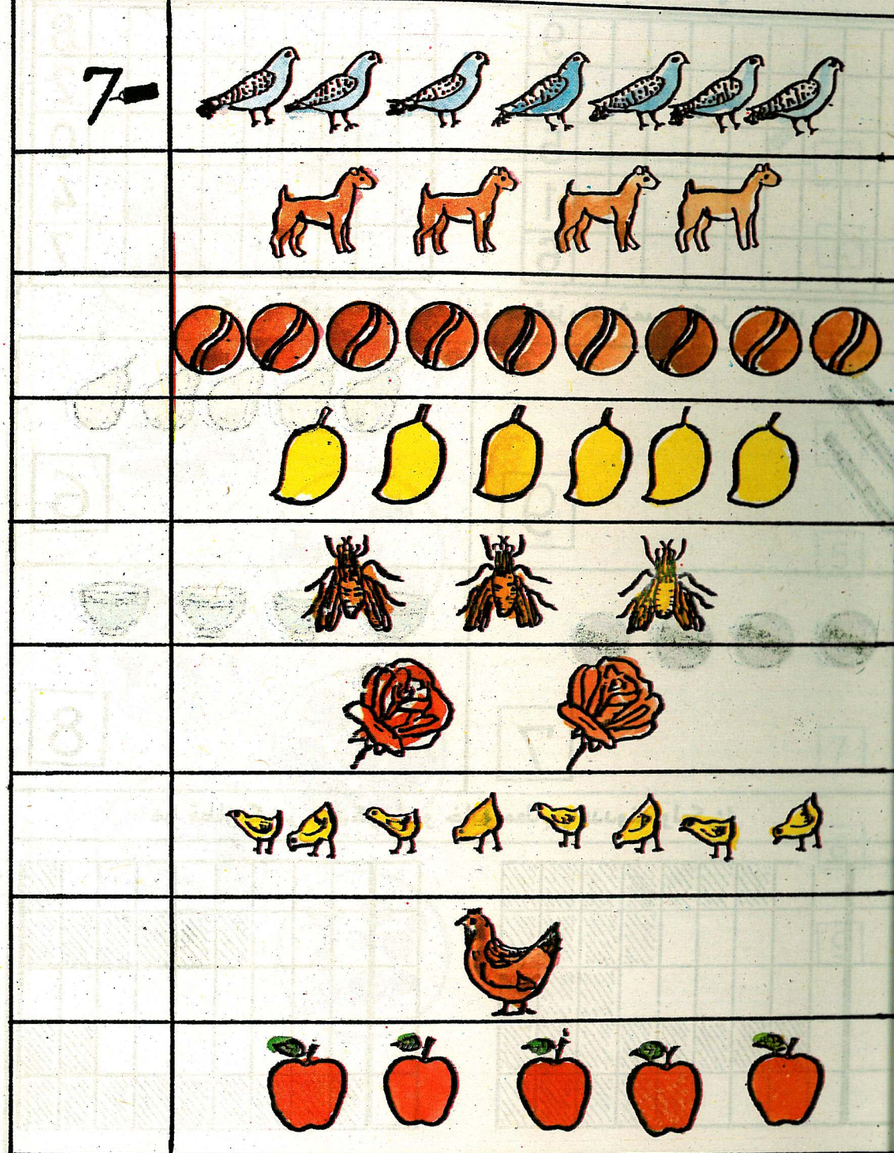

جائزه 5،

د ورکړے شوو عددونو مطابق خانې رنګ کړئ!

9	8
3	2
5	0
1	4
6	7

د ورکړے شوو عددونو مطابق د څیزونو شمېر مکمل کړئ!

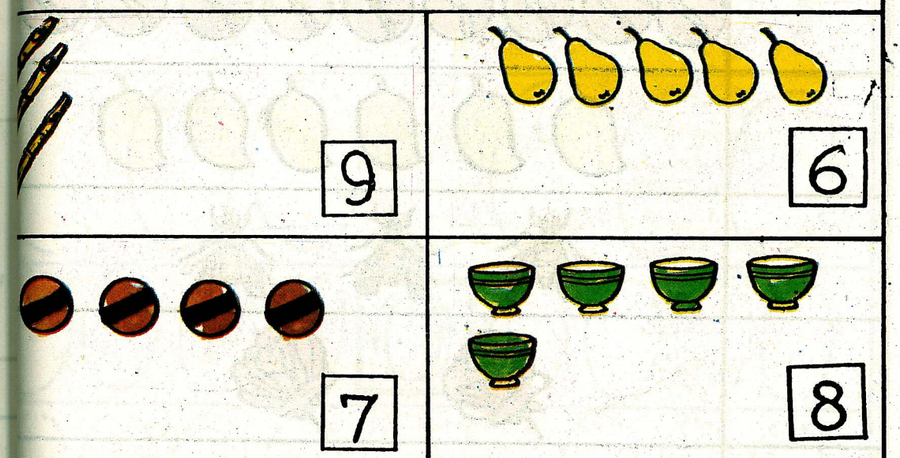

هر قطار کښې د ډکو شوو خانو مطابق عددونه ولیکئ!

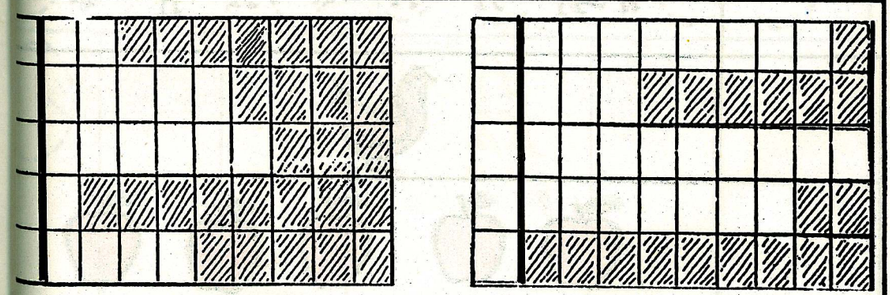

تصویرونه سهی عدد سره یوځایې کړئ!

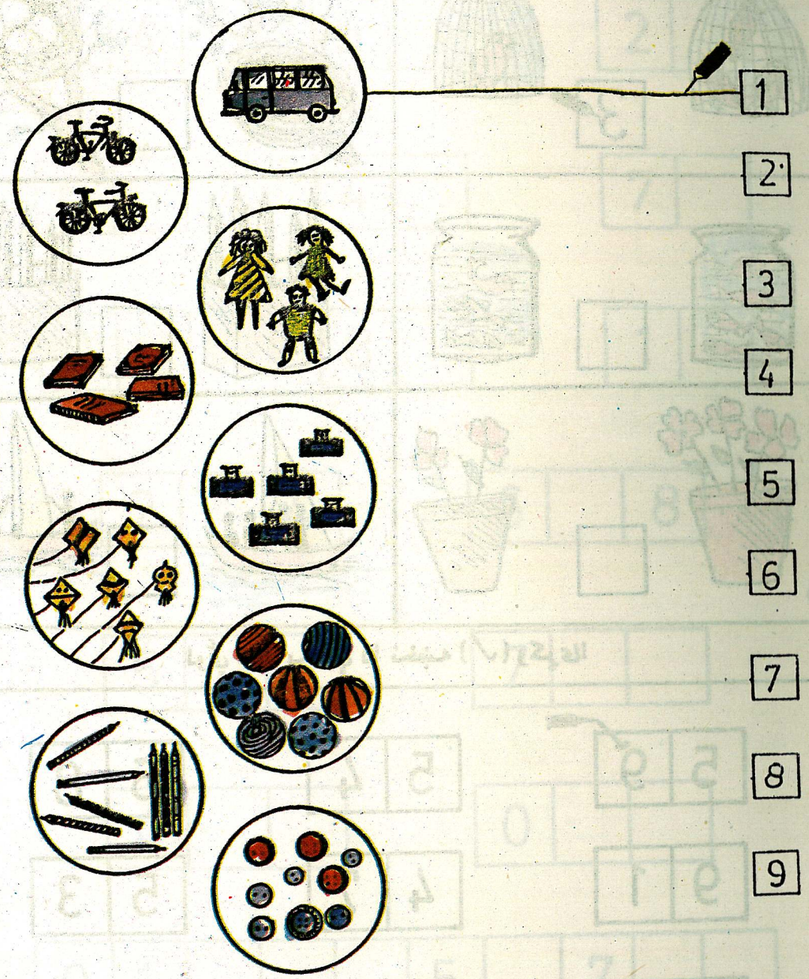

هره خانه کښې د زیاتو ورکړے شوو څیزونو دپاره عددونه ولیکئ!

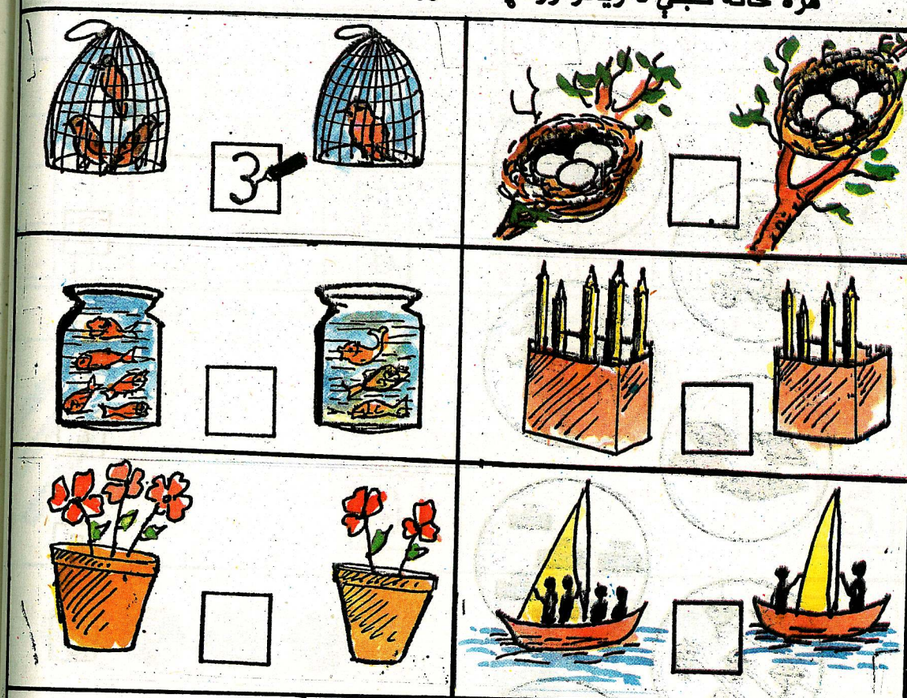

لوئې عدد باندې دا نخښه (✓) وکړئ!

5 9	5 4	6 8
9 1	4 7	5 3
6 3	9 7	8 2

خالی خانو کښې ورپسې عددونه ولیکئ!

3 4	5	2
6	4	7
0	8	1

2 4	6 8
5	7
4	0

0 1 5 7

هره خانه کښې ورکړے شوی عدد نه مخکښینے عدد ولیکئ!

3 2	7	5
6	4	2
1	9	8

9	8		

5			2	

6			3		

د عددونو نقطې د ترتیب مطابق یوځائې کړئ او شکل مکمل کړئ!

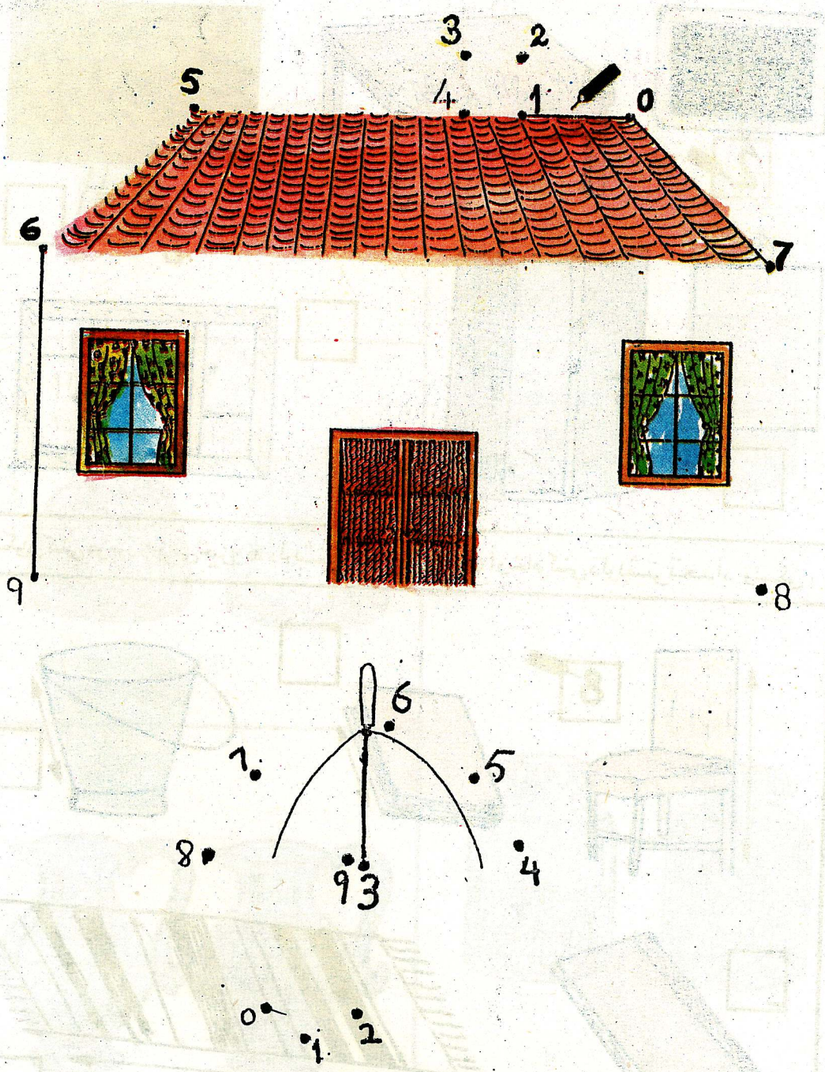

کمره کښې موجود لاندینۍ څیزونه دلویشتو په ذریعه ناپ کړئ او خانو کښې دلویشتو تعداد ولیکئ!

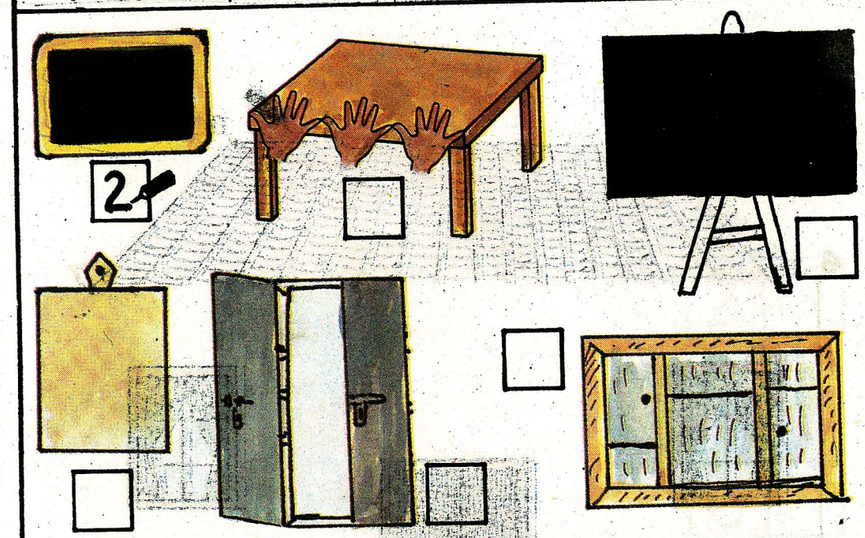

سکول کښې موجود لاندینۍ څیزونه دلویشتو په ذریعه ناپ کړئ او خانو کښې دلویشتو تعداد ولیکئ!

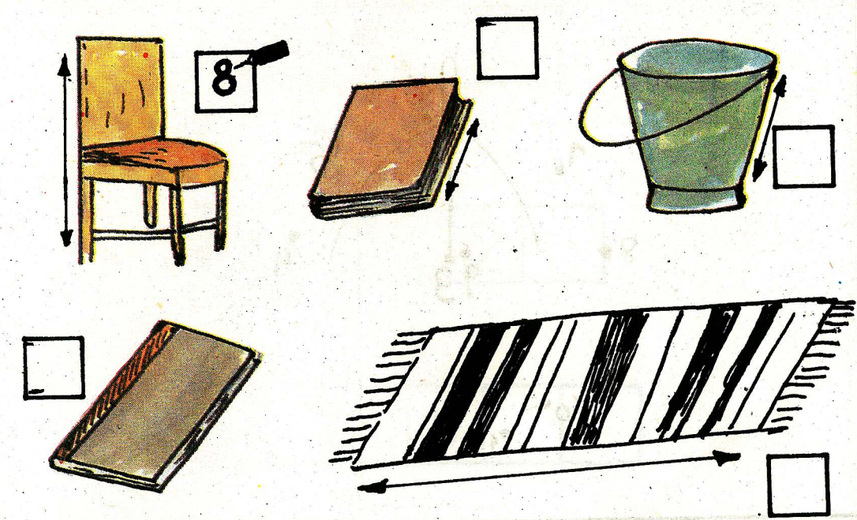

زیات ډک شوو لوښو باندې دا نخښه (✓) وکړئ!

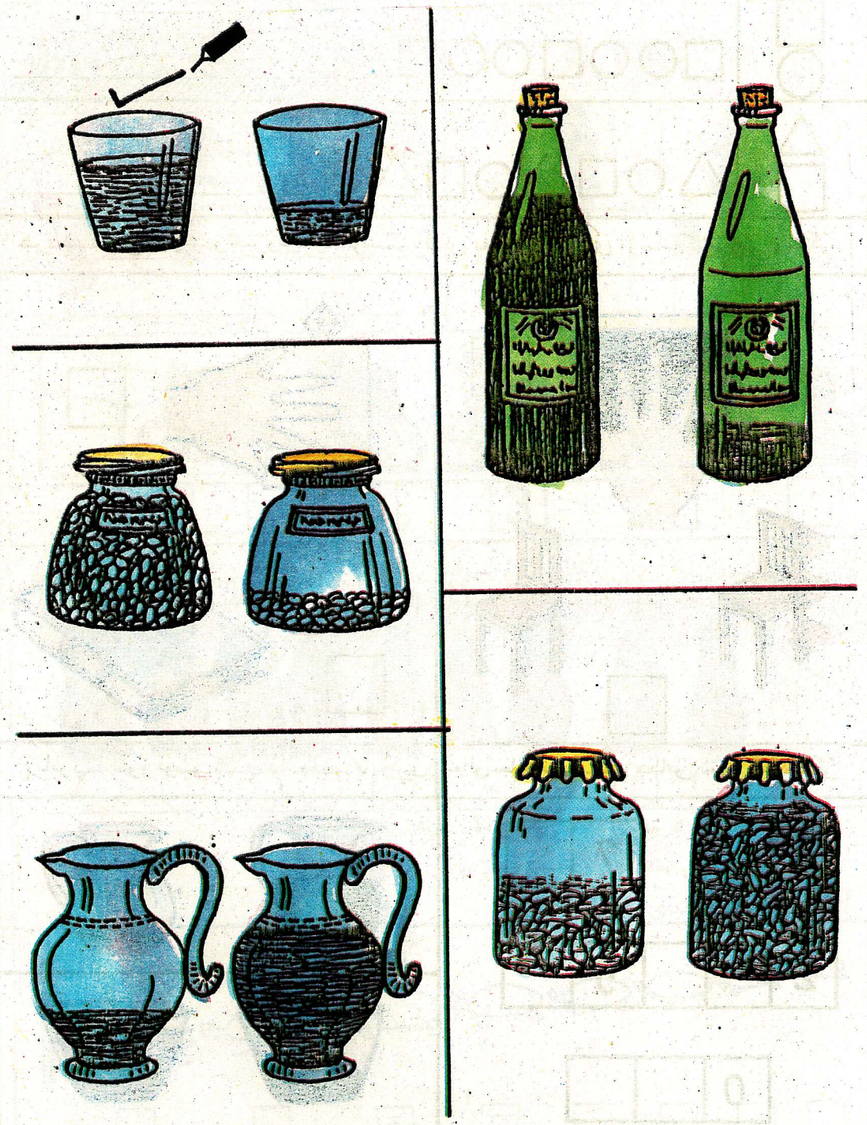

حاڼه (6)

ورکړے شوې نمونې په کرښه جوړې کړئ!

□○○□○○□ _____

△○□△○□△○ _____

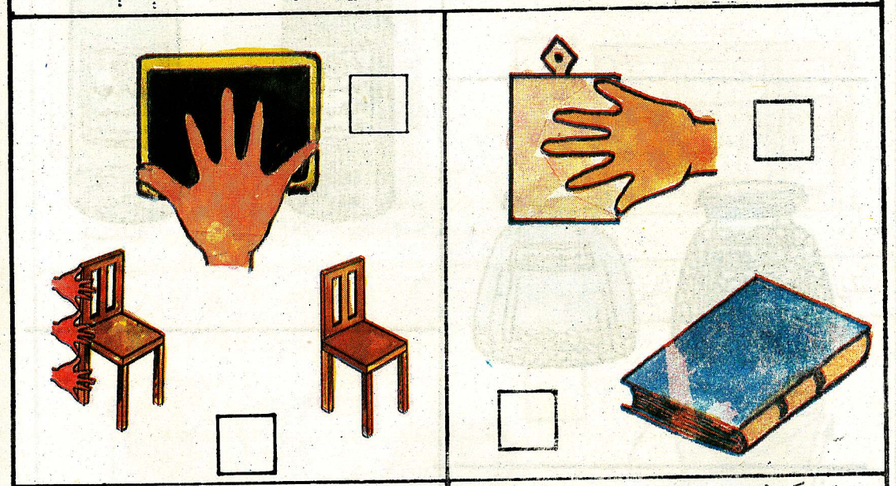

هر دحصه کښې د موجودو څیزونو ناپ د لوېشتو یا لاس په ذریعه وکړئ او خانه کښې ئې ولیکئ!

زیاتو ډک شوو لوښو باندې د انځښه (✓) وکړئ!

خالی خانوکښې د ترتیب مطابق سهی عدد ولیکئ!

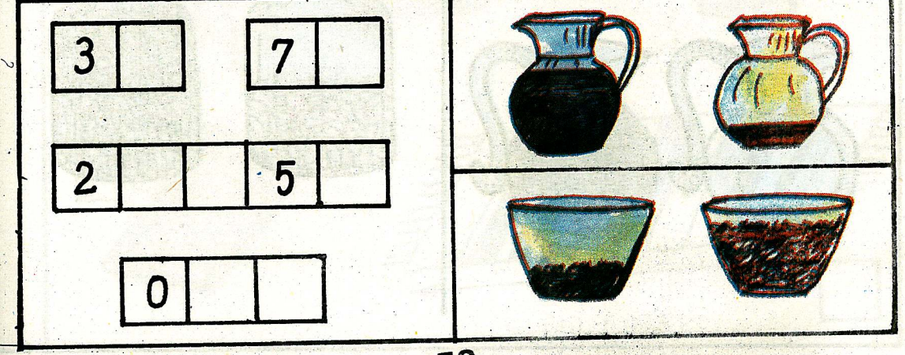

تصویرونو کښې د درجو ترتیب معلوم کړئ او خانو کښې ئې عددونه ولیکئ

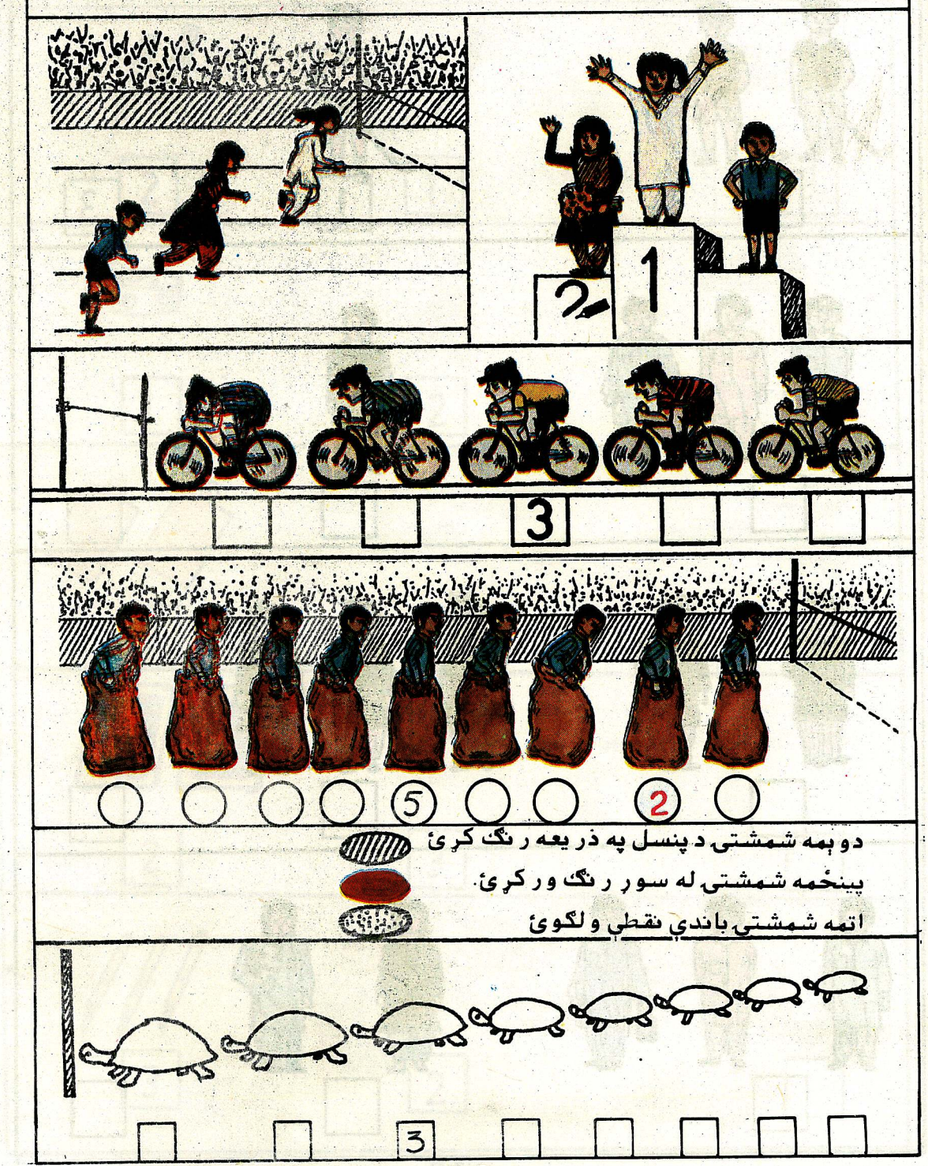

دوېمه شمشتی د پنسل په ذریعه رنګ کړئ

پینځمه شمشتی له سور رنګ ورکړئ.

اتمه شمشتی باندې نقطې ولګوئ

د هر ګروپ نه لاندې خانه کښې عدد ولیکئ او اخری خانه کښې ئې شمېر ولیکئ!

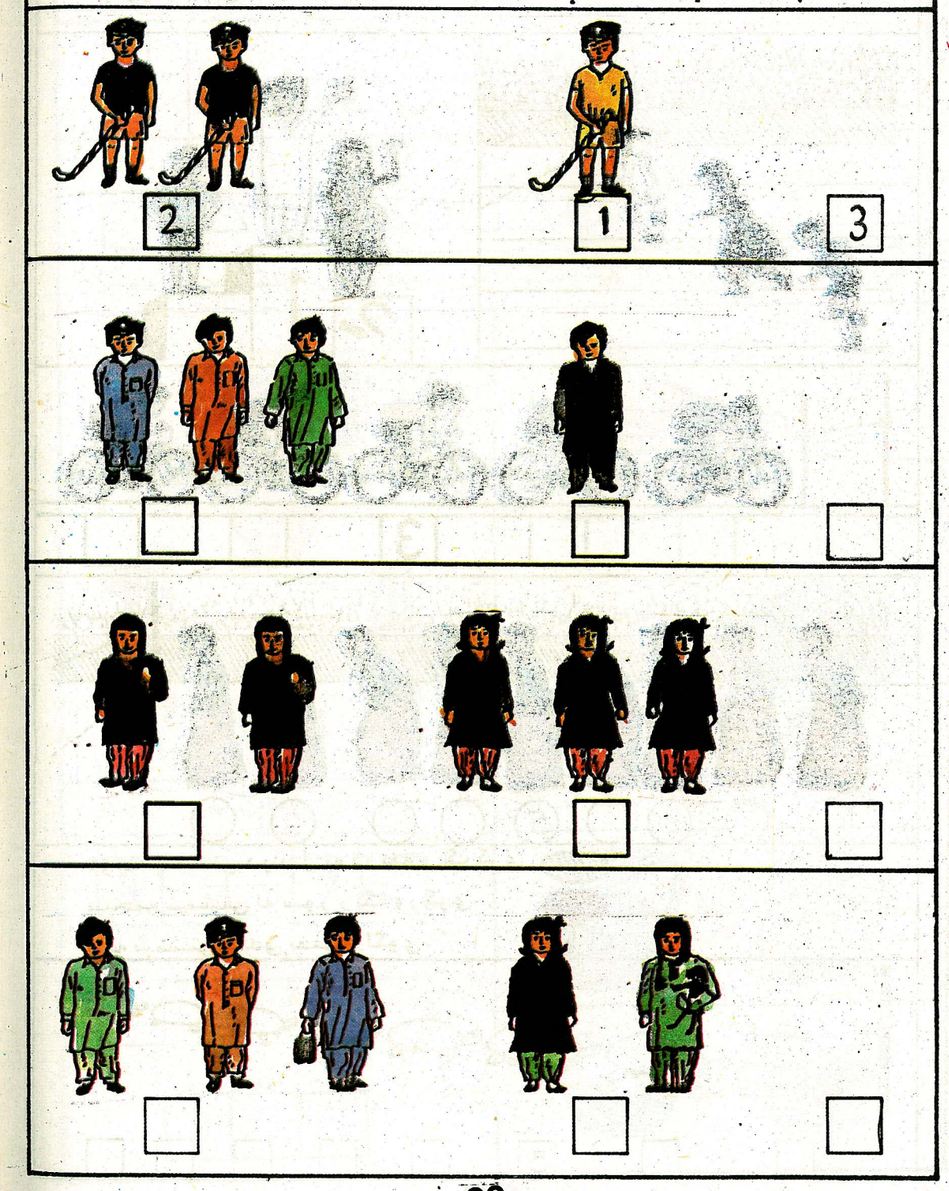

د ورکړے شوی عدد مطابق شیزونه جوړ کړئ او اخری خانه کښې د ټولو شیزونو شمېر ولیکئ!

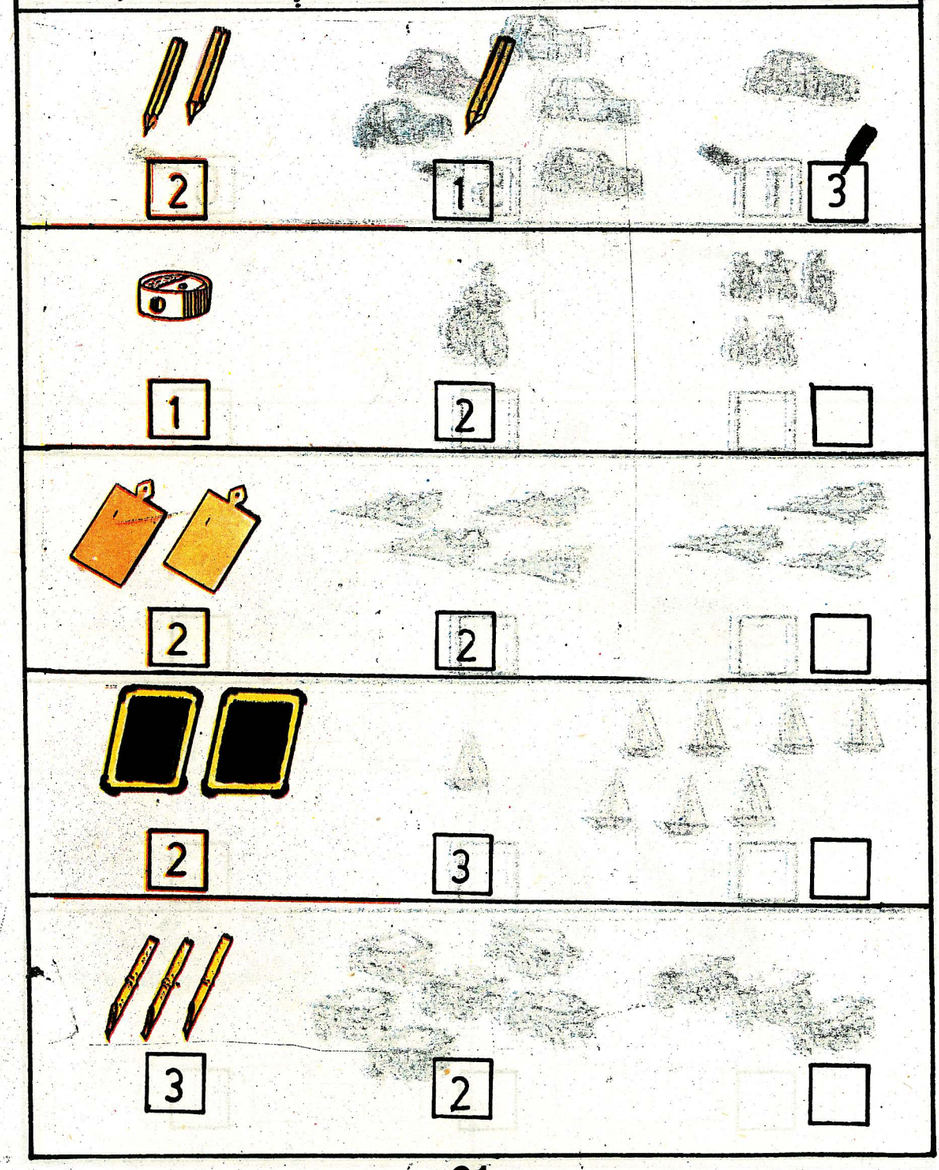

هره خانه کښې د څیزونو شمېر ولیکئ او اخری خانه کښې ئې مکمل شمېر ولیکئ!

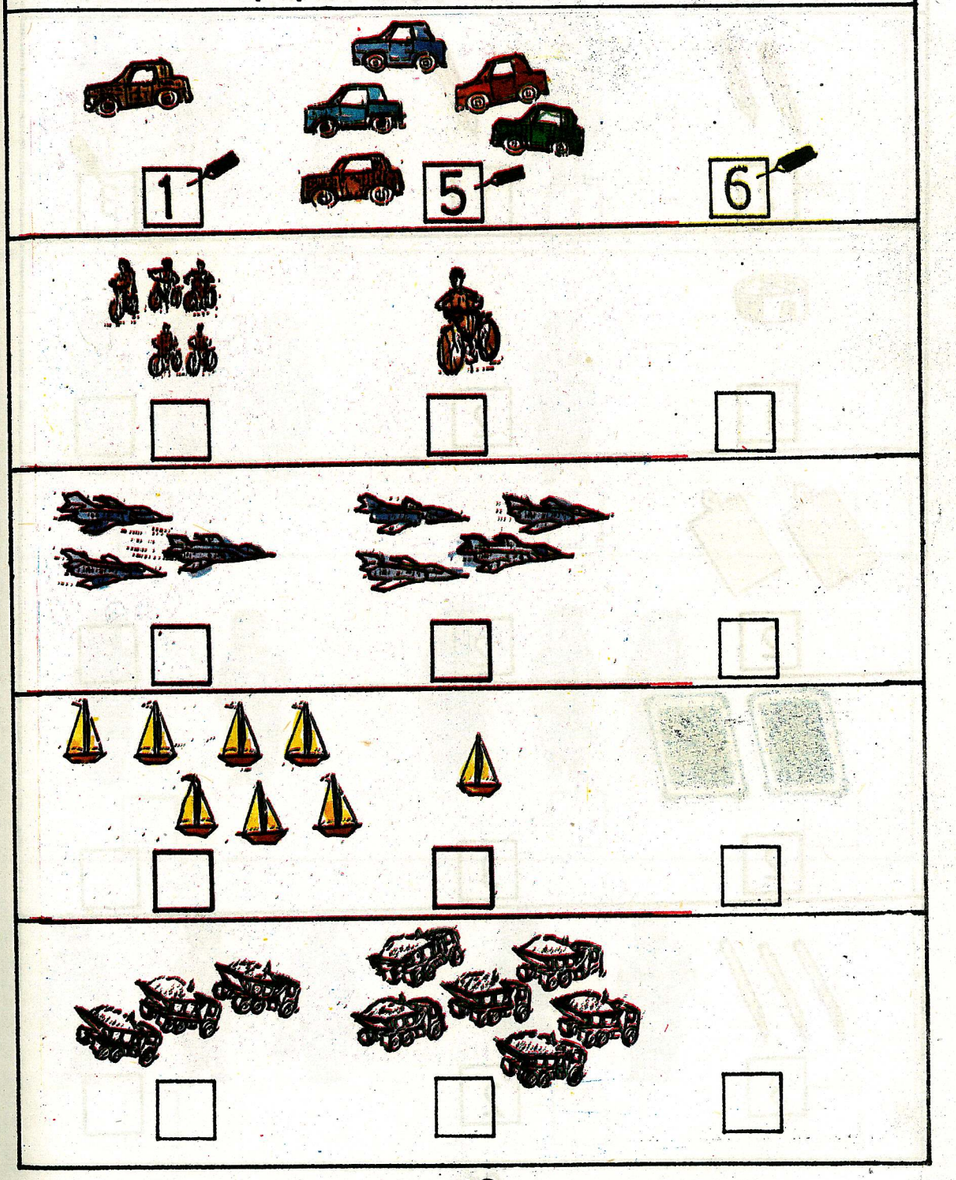

عددي جملې ولیکئ او سوالونه حل کړئ

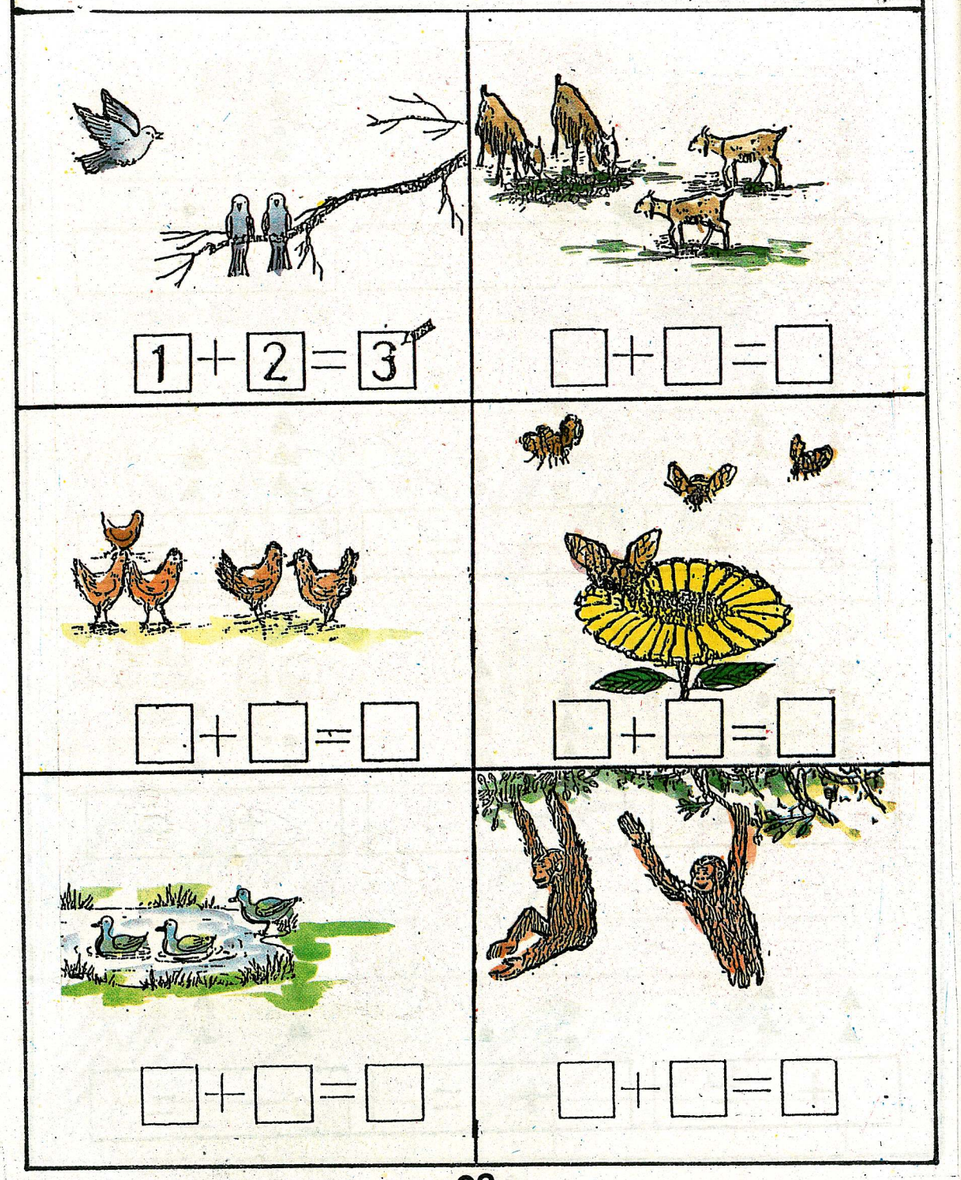

گروپ کښې د شکلونو تعداد ولیکئ او جمع ئې کړئ!

4+3=7

+ =

+ =

+ =

+ =

+ =

+ =

+ =

+ =

+ =

گروپ کښې د څیزونو تعداد ولیکئ او جمع ئې کړئ!

0 + 3 = 3

+ = ?

+ =

+ =

+ =

+ =

+ =

+ =

+ =

+ =

+ =

+ =

جمع کړئ!

2 + 2 =	4 + 4 = 8
2 + 4 =	3 + 2 =
6 + 3 =	4 + 3 =
3 + 3 =	3 + 1 =

جائزه 7

د څیزونو تعداد ولیکئ او جمع ئې کړئ!

1 + 3 =	+ =
+ =	+ =

جمع کړئ!

5 + 2 =	2 + 3 =
+ =	+ =

هره خانه کښې ټولې څومره روپۍ دي، بکس کښې سمې رقم ولیکئ

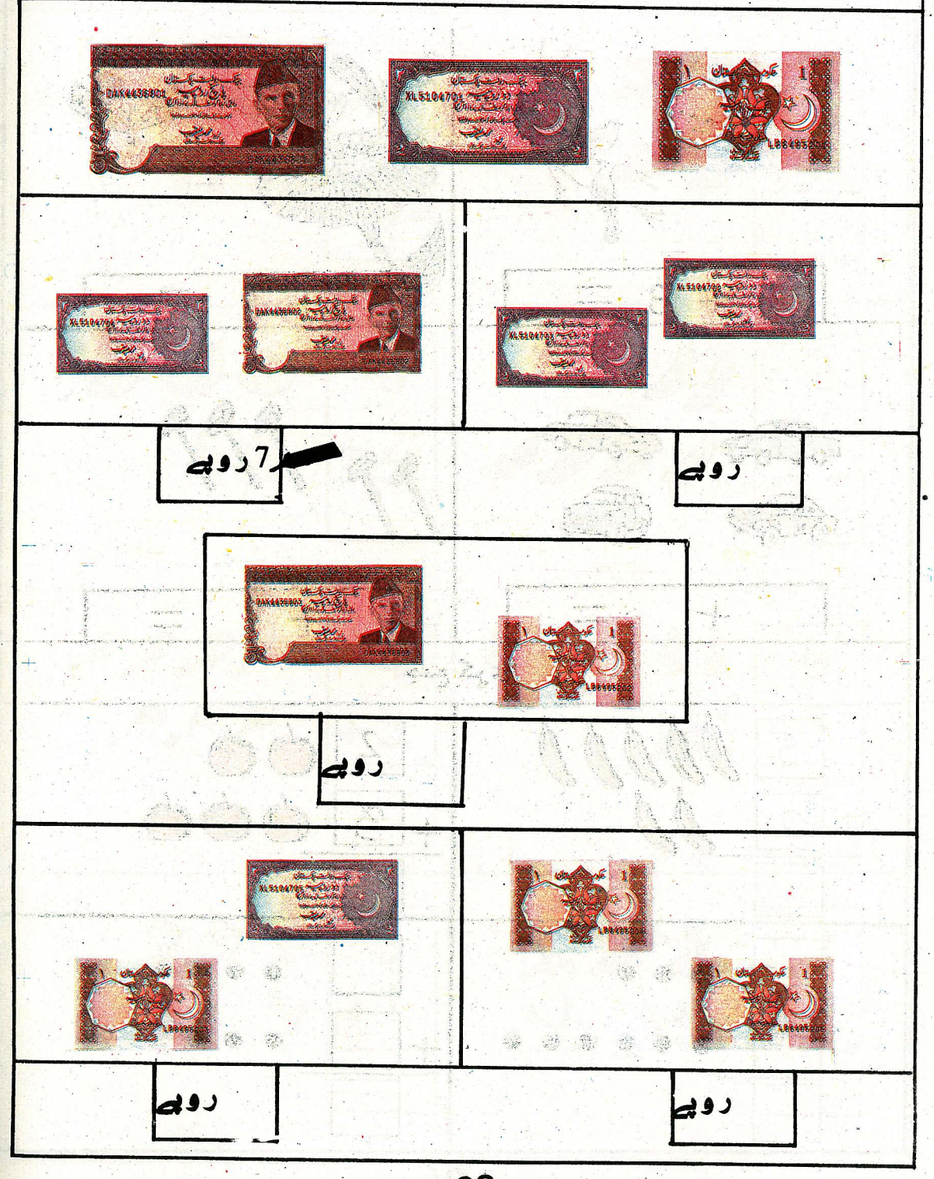

د تصویرونو تعلق معلوم کړئ، خالی خانو کښې عددونه ولیکئ او تفریق ئې کړئ!

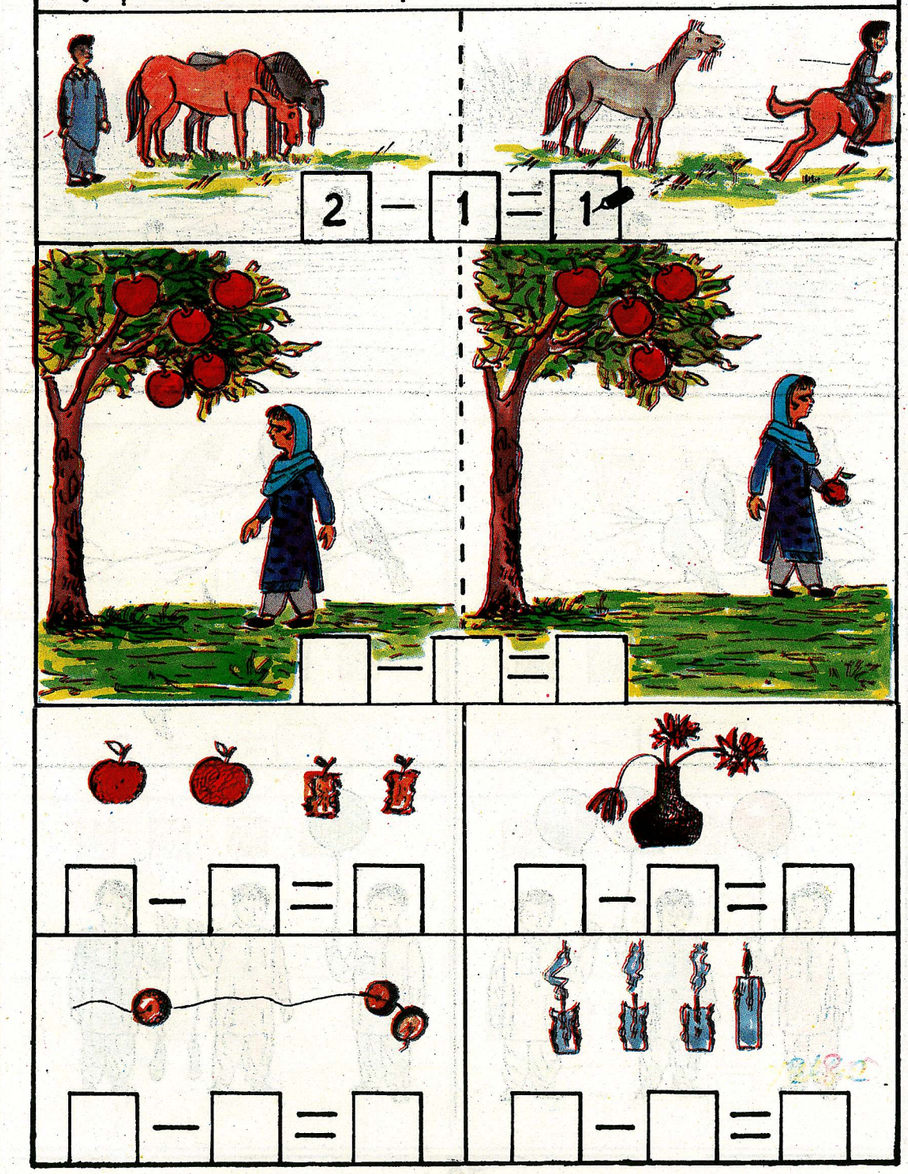

د تصویرونو تعلق معلوم کړئ او عددی قصې بیان کړئ!

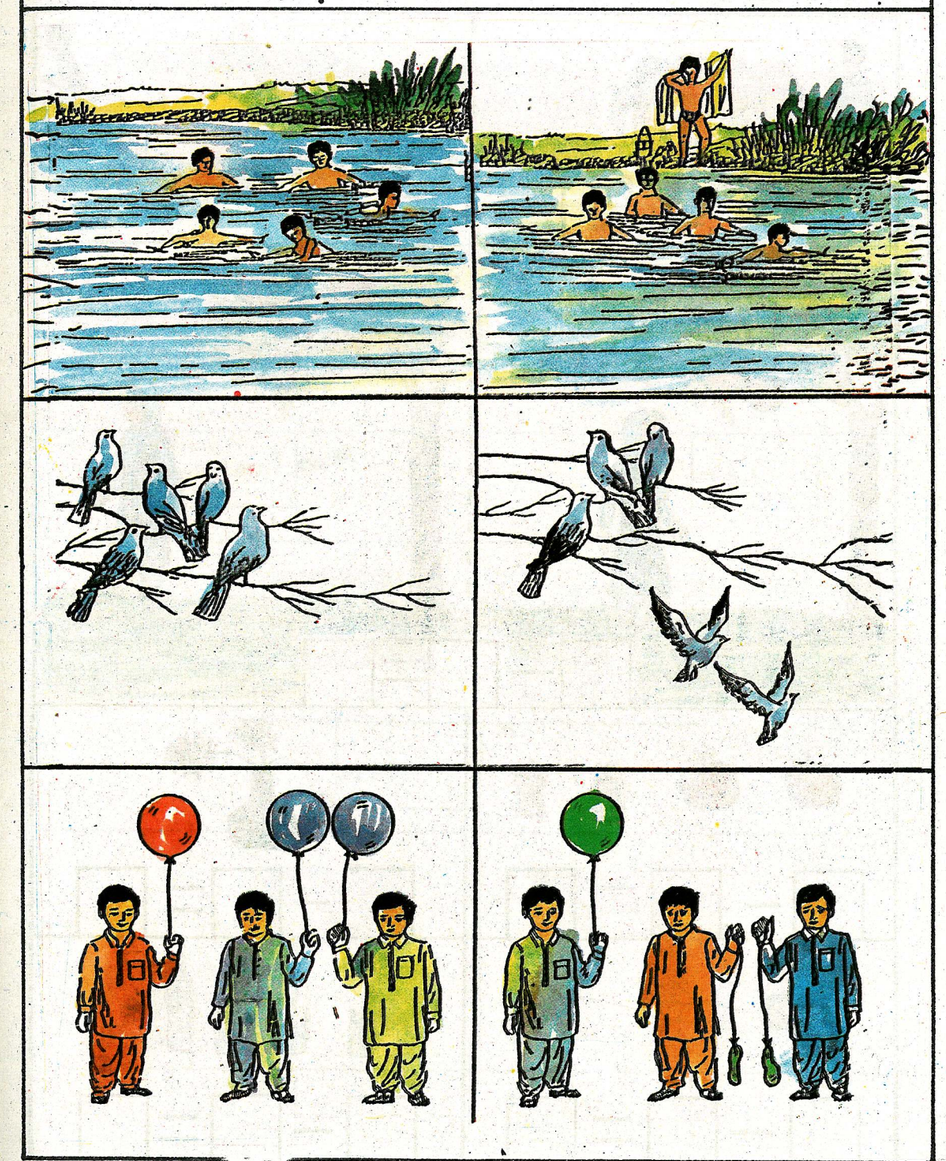

په څیزونو دا نخښه (x) ولګوئ او تفریق ئې کړئ!

5 - 2 = ☐	4 - 3 = 1
5 - 3 = ☐	2 - 1 = ☐
3 - 2 = ☐	4 - 1 = ☐
3 - 1 = ☐	5 - 1 = ☐
5 - 4 = ☐	4 - 2 = ☐
5 - 3 = ☐	3 - 2 = ☐

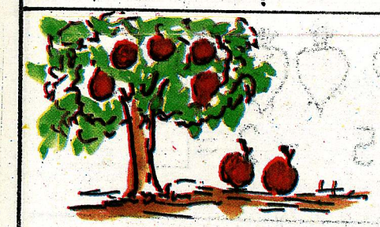

خالی خانو کښې متعلقه عدد ولیکئ او تفریق ئې کړئ!

7 — 2 = 5

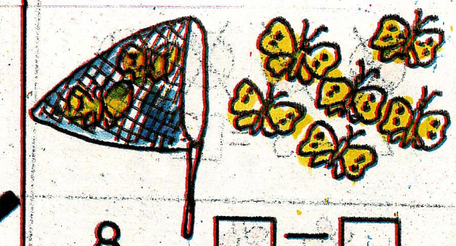

8 — ☐ = ☐

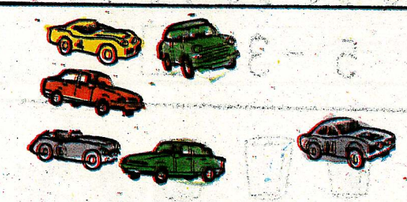

6 — ☐ = ☐

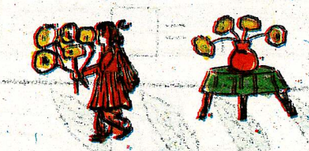

9 — ☐ = ☐

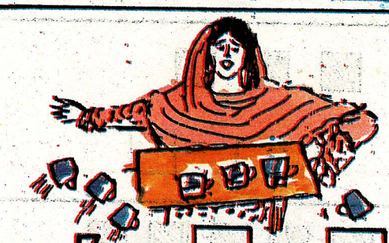

7 — ☐ = ☐

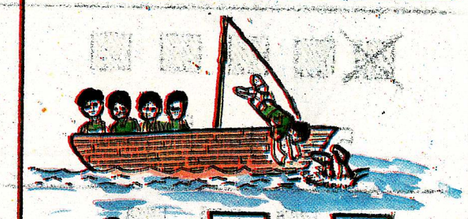

6 — ☐ = ☐

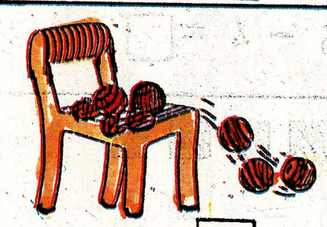

8 — ☐ = ☐

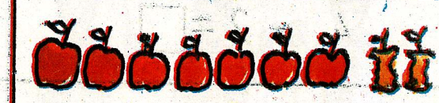

9 — ☐ = ☐

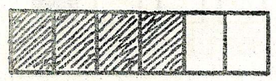

خالی خانه کښې متعلقه عدد ولیکئ او تفریق ئې کړئ!

6 — 4 = 2

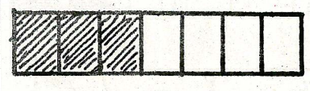

7 — ☐ = ☐

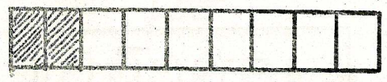

9 — ☐ = ☐

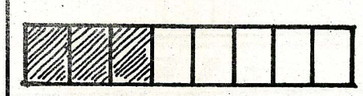

8 — ☐ = ☐

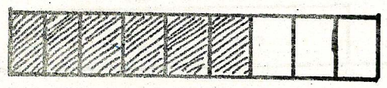

9 — ☐ = ☐

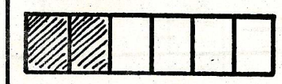

6 — ☐ = ☐

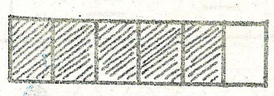

6 — ☐ = ☐

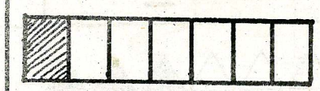

7 — ☐ = ☐

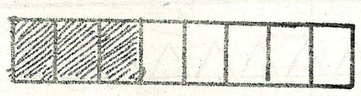

8 — ☐ = ☐

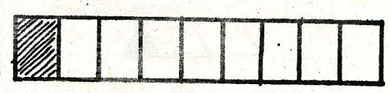

9 — ☐ = ☐

ګروپ کښې د شکلونو شمېر ولیکئ او تفریق ئې کړئ!

6 − 2 = 4	− =
− =	− =
− =	− =
− =	− =
− =	− =
− =	− =

تفریق کړئ!

9 − 2 = 7	5 − 4 =
8 − 3 =	7 − 3 =
9 − 5 = 4	− =
− =	− =

جائزہ 8

تفریق کریں

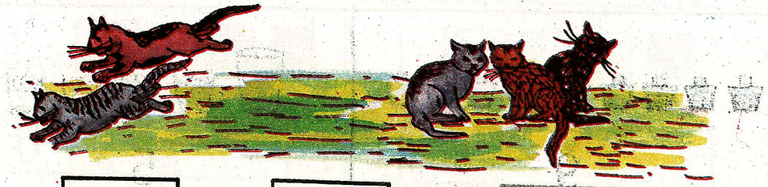

□ — □ = □

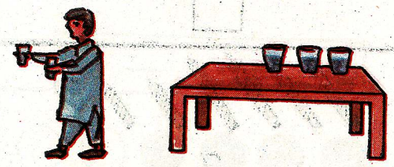

□ — □ = □

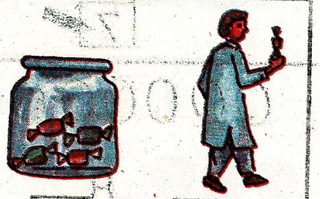

□ — □ = □

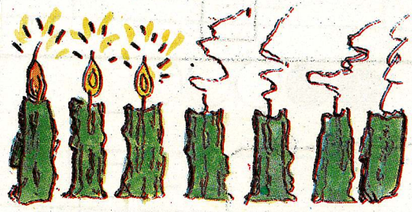

□ — □ = □

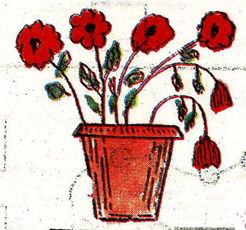

□ — □ = □

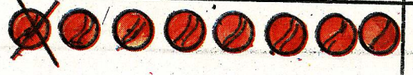

□ — □ = □

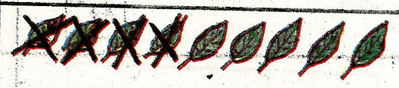

□ — □ = □

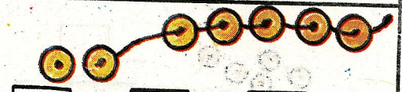

□ — □ = □

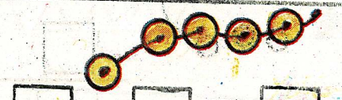

□ — □ = □

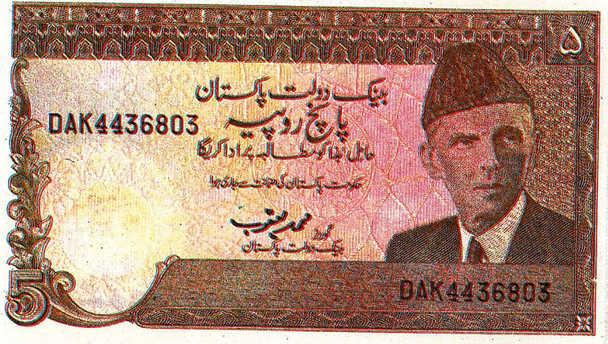

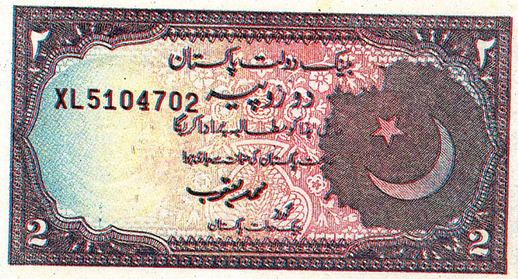

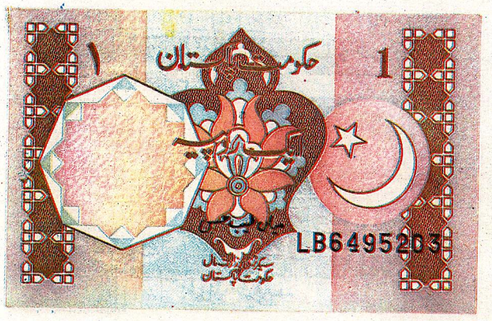

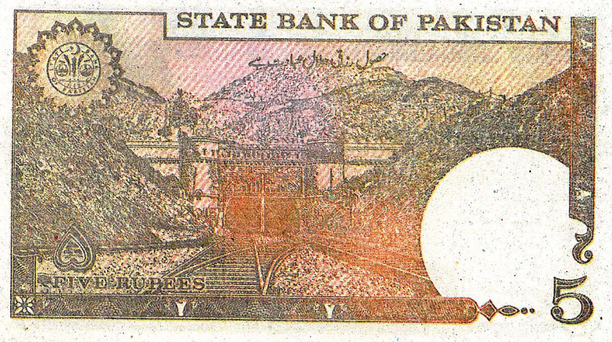
STATE BANK OF PAKISTAN
FIVE RUPEES
5

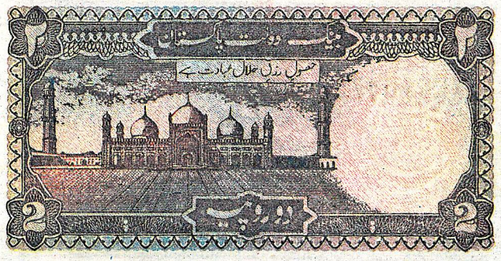
2

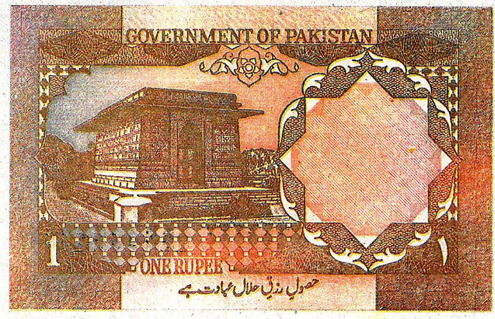
GOVERNMENT OF PAKISTAN
1
ONE RUPEE

3947

تعداد	قیمت	سیریل نمبر
40,000	9.25	

مطبع ۔ میسرز پاور پرنٹرز ۔ پشاور